Founder: Rev Fr Edward Becharas (1935)

Catholic High School
End-Of-Year Examination 2007
Mathematics
Primary 1

100

Name:_____( )

Class: Primary 1 _____

Date: 25th October 2007

Duration: 1 h 15 min

Parent's Signature : _____

There are 3 sections consisting of **24 pages** in this paper.

Section A: Multiple-Choice Questions (MCQ)	20 x 2 marks
Section B: Open-Ended Questions	20 x 2 marks
Section C: Story Sums	5 x 4 marks

www.misskoh.com

Section A: Multiple-Choice Questions (20 x 2 marks)

Choose the correct answer and write its number in the bracket provided.

1. Which of the following set of pictures shows eight?

(1) 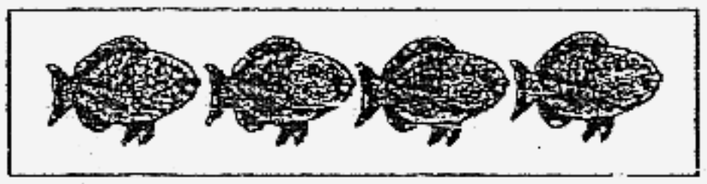

(2) 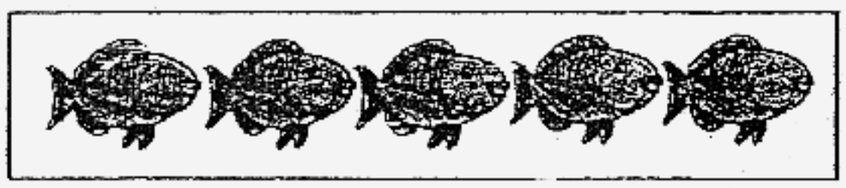

(3) 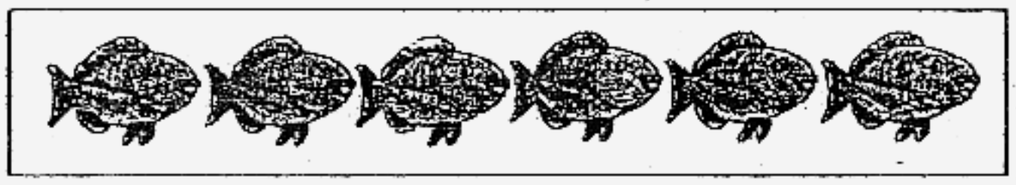

(4) 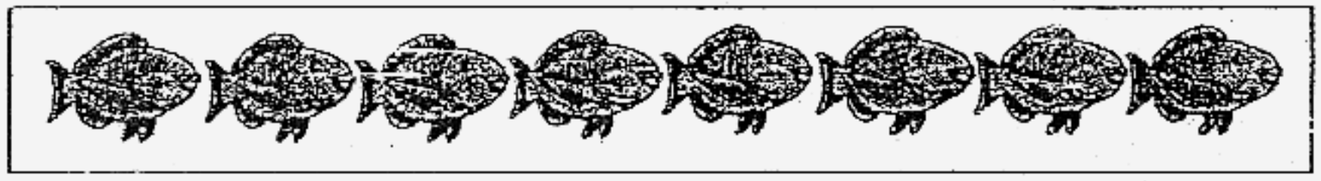

( )

2.

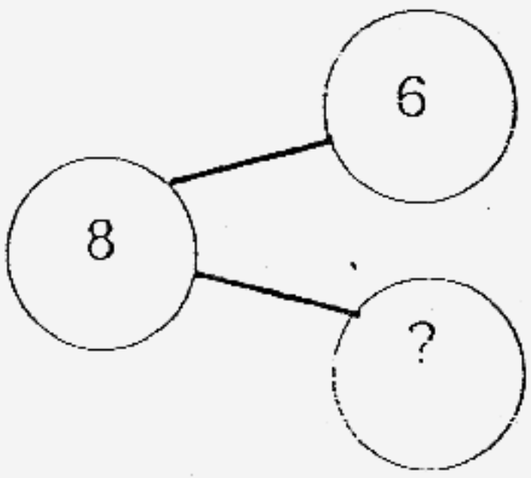

Look at the number bond below. What is the missing number?

(1) 6

(2) 2

(3) 8

(4) 4 ( )

www.misskoh.com

3.

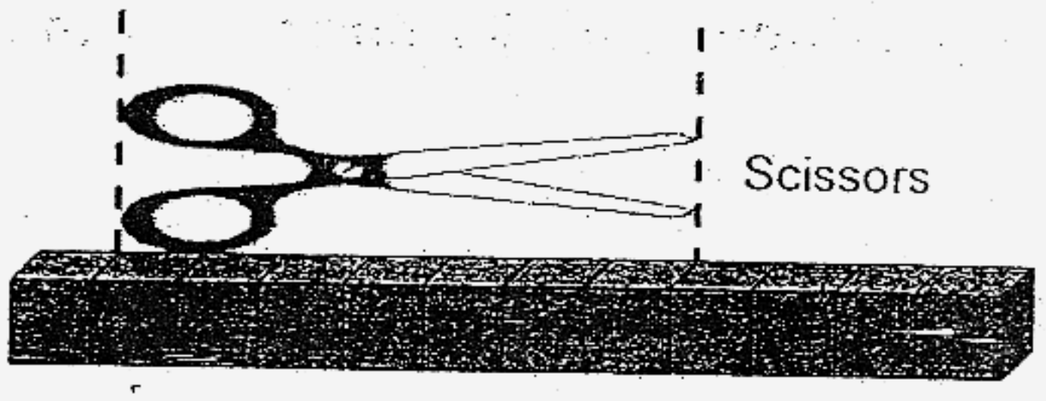

Look at the picture below.

The pair of scissors is _____ 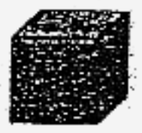 long.

(1) 6

(2) 7

(3) 8

(4) 11 ( )

4. 4 groups of 9 is the same as _____.

(1) 4 + 9

(2) 4 + 4 + 4 + 4

(3) 9 + 9 + 9 + 9

(4) 9 + 9 + 9 + 9 + 9 + 9 + 9 + 9 + 9 ( )

www.misskoh.com

5.

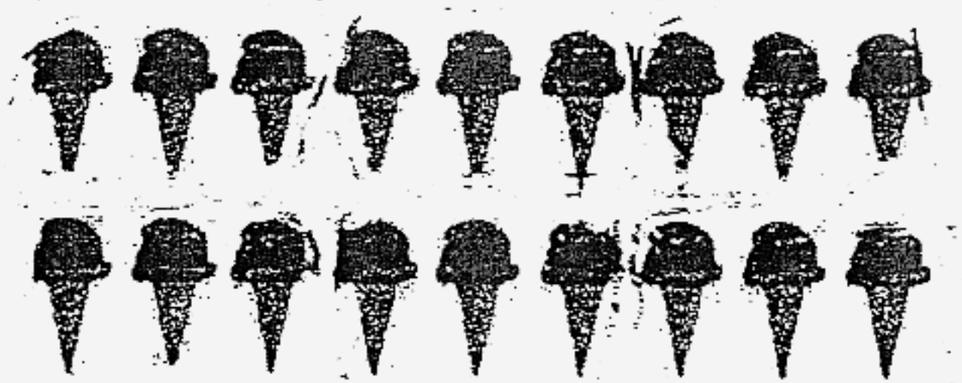

18 cones of ice-cream can be grouped exactly into _____ groups of 3.

(1) 6

(2) 2

(3) 3

(4) 8 ( )

6. 47 + 16 = _____.

(1) 31

(2) 53

(3) 54

(4) 63 ( )

7. 74 = 2 tens _____ ones.

(1) 24

(2) 34

(3) 54

(4) 4 ( )

www.misskoh.com

8.

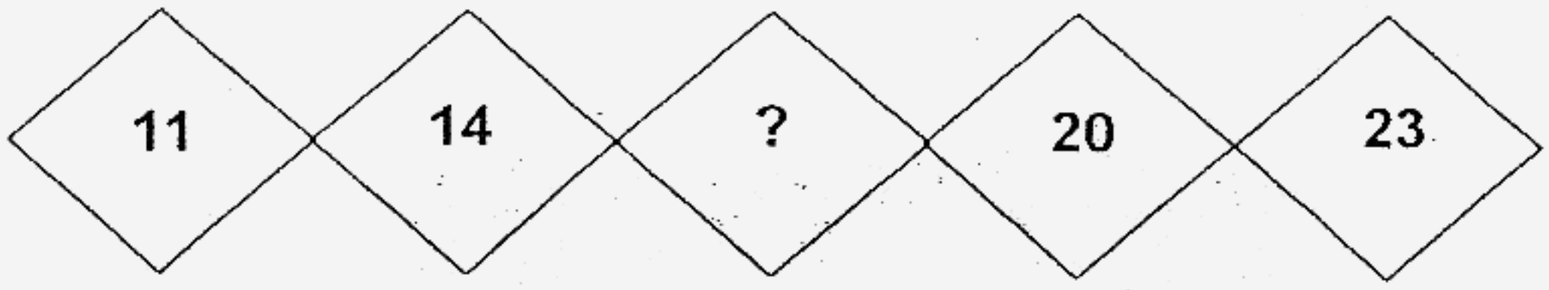

Study the number pattern below. What is the missing number?

(1) 15

(2) 16

(3) 17

(4) 18 ( )

9.

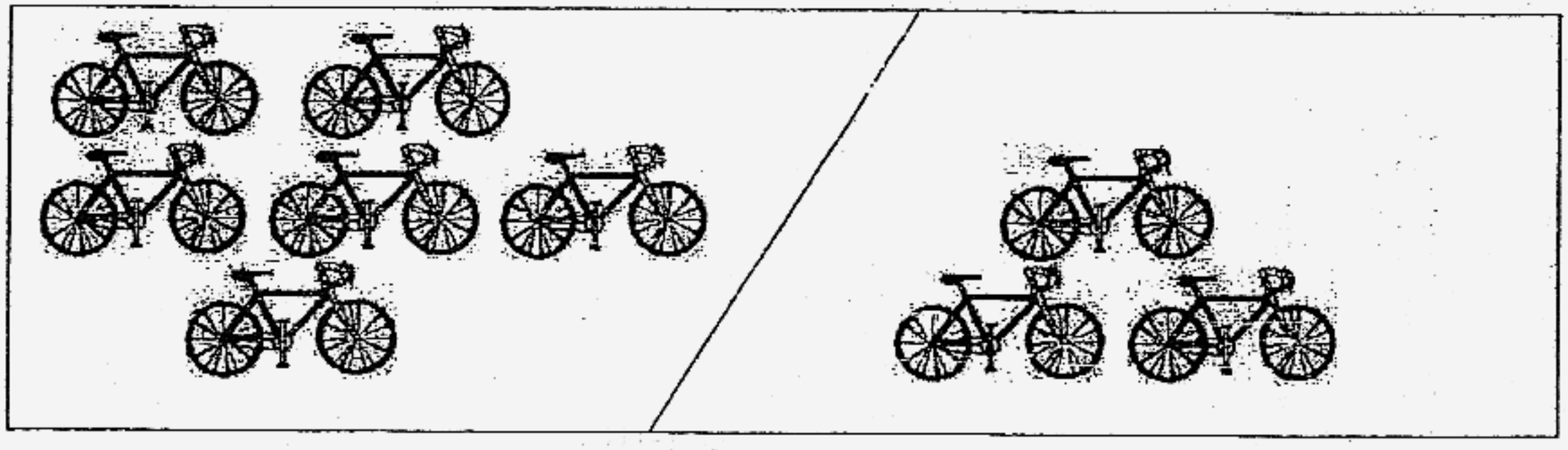

Which one of the following set of answers best describes the picture below?

(1) 3 and 4 make 7

(2) 3 and 5 make 8

(3) 3 and 6 make 8

(4) 3 and 6 make 9 ( )

www.misskoh.com

10.

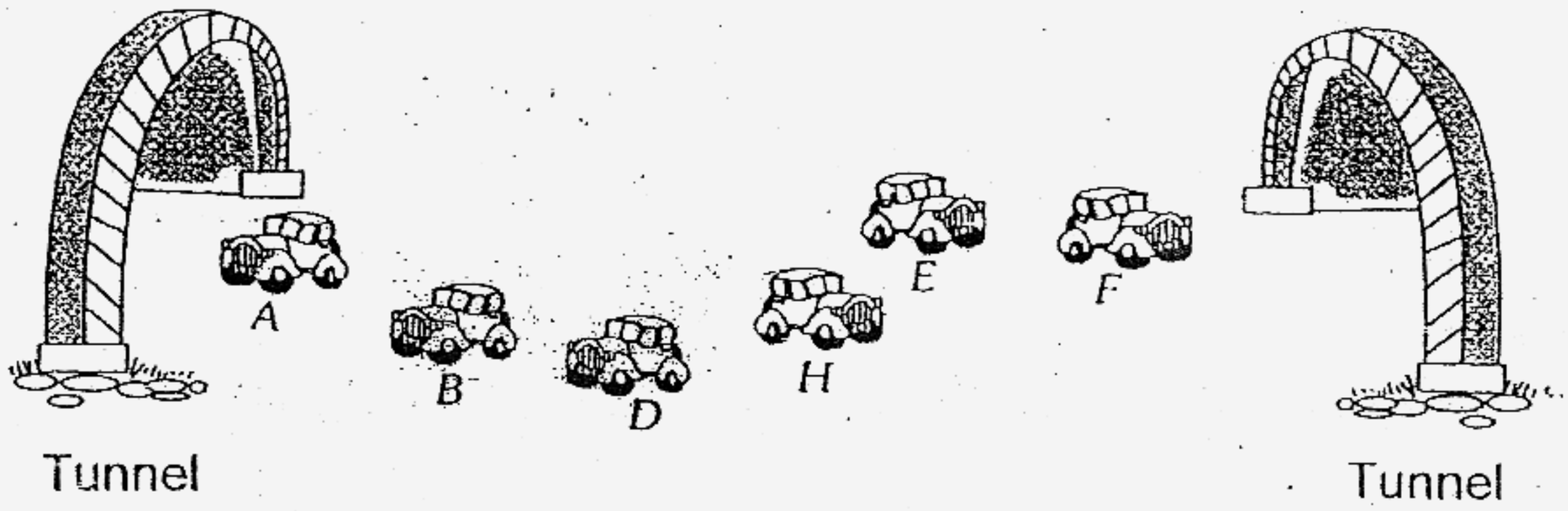

Look at the picture below. Which car is at the 2nd position from the tunnel on the left ?

(1) A

(2) B

(3) E

(4) F ( )

11.

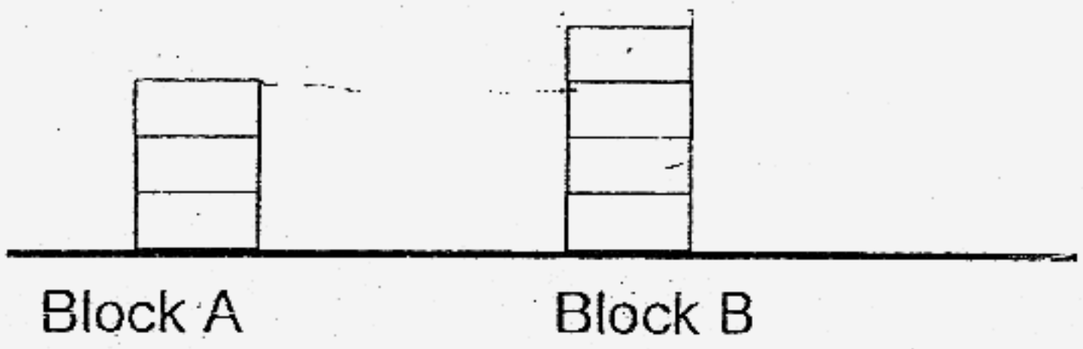

Look at the blocks below.

Each ☐ stands for 1 unit.

How many units must be added to Block B so that Block B will be taller than Block A by 5 units?

(1) 5

(2) 2

(3) 3

(4) 4 ( )

www.misskoh.com

12.

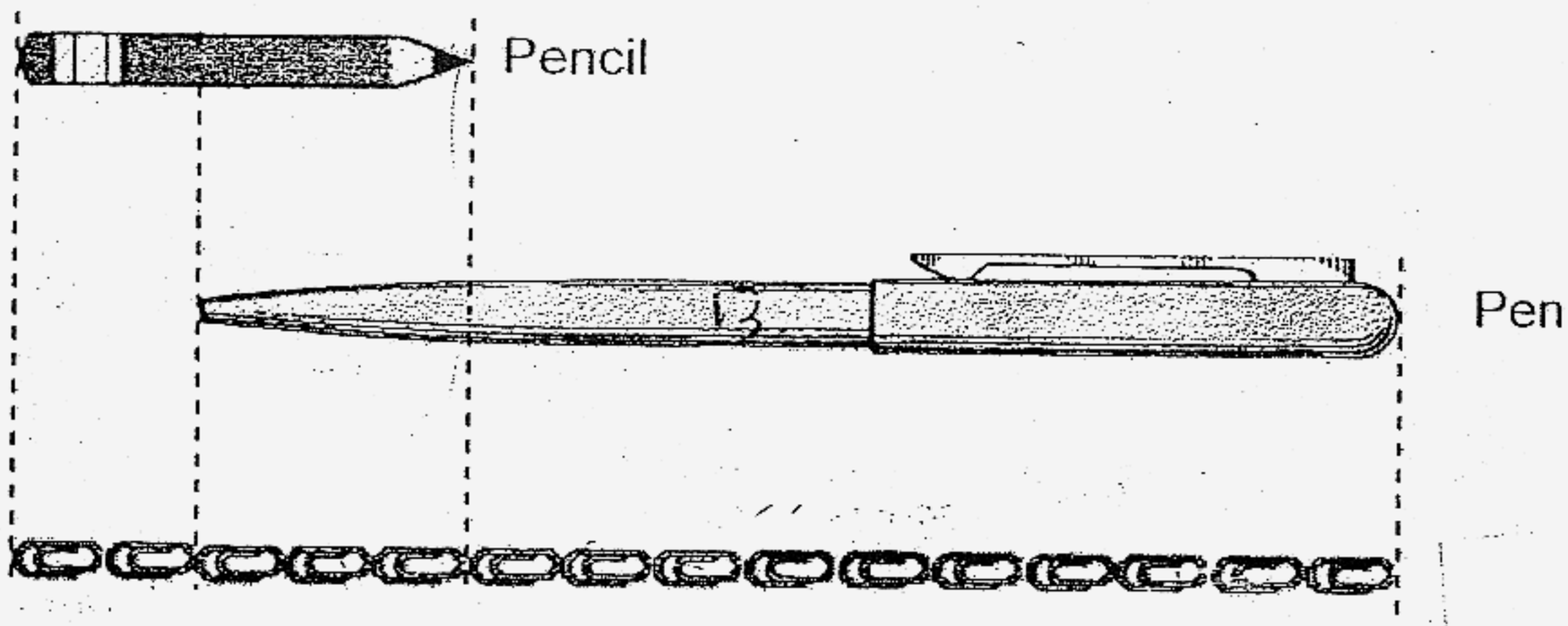

Look at the picture below.

The pen is _____ longer than the pencil.

(1) 8

(2) 10

(3) 3

(4) 4

( )

13.

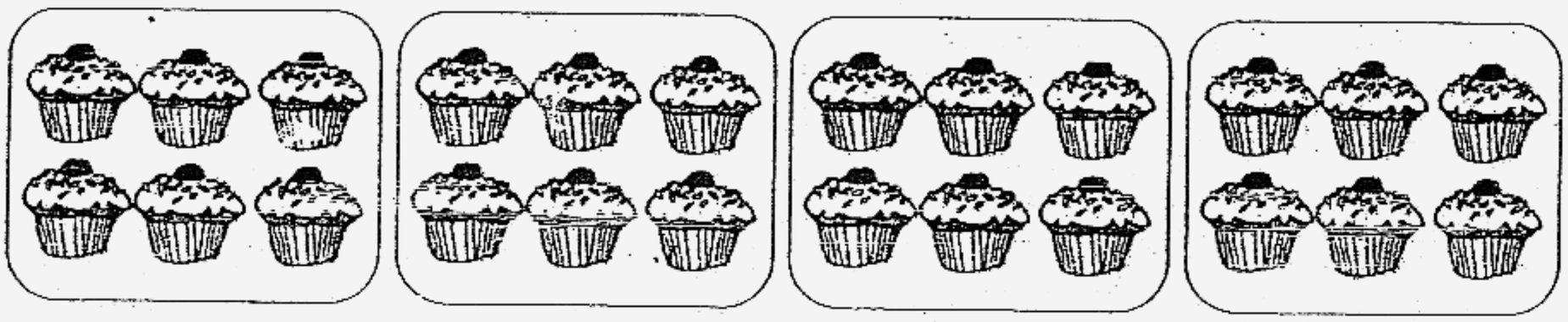

There are 6 cupcakes on each tray. How many cupcakes are there altogether?

(1) 6

(2) 12

(3) 18

(4) 24

( )

www.misskoh.com

14.

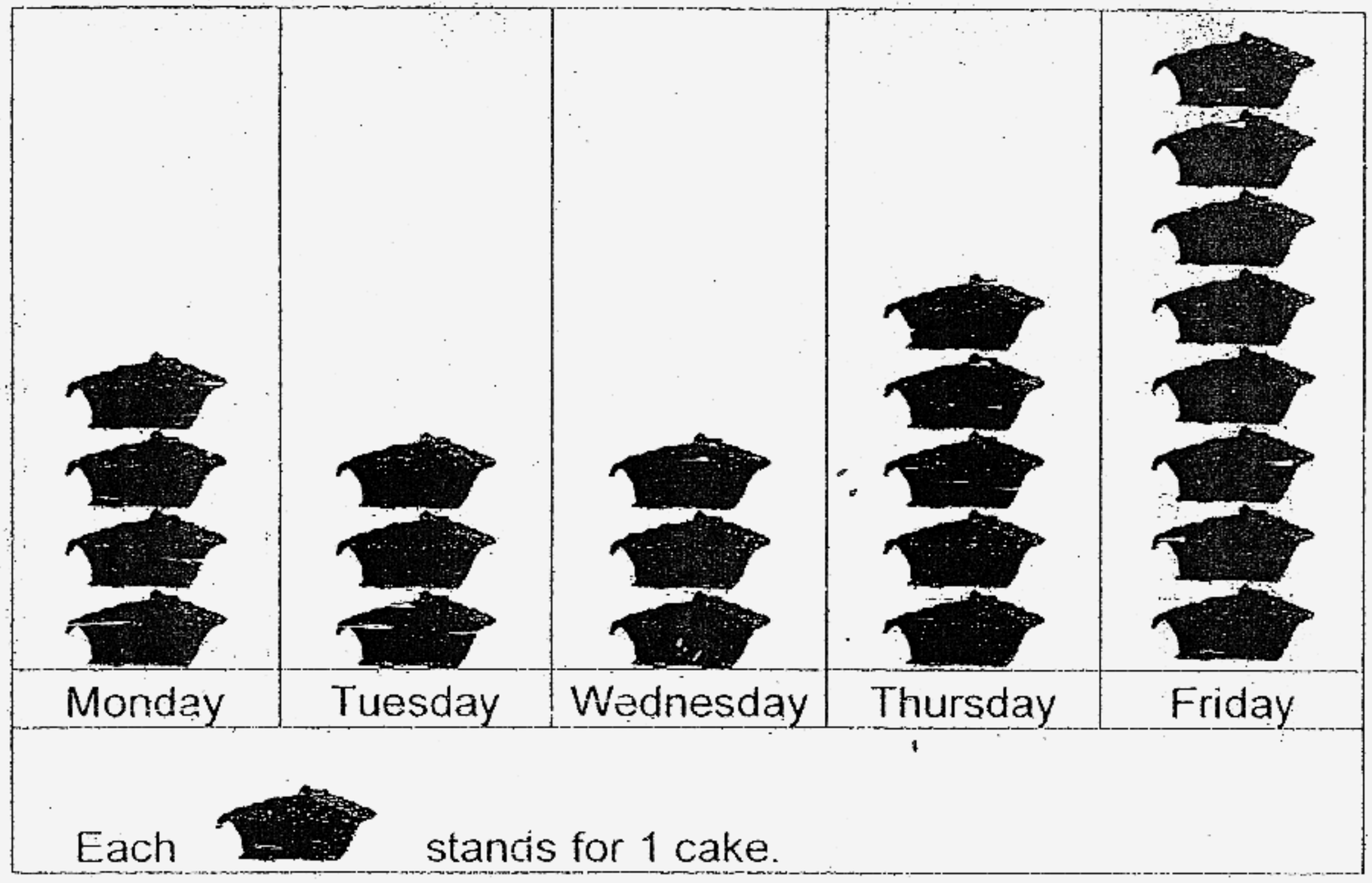

The picture graph below shows the number of cakes sold in a shop from Monday to Friday.

How many more cakes were sold on Friday than on Monday?

(1) 12

(2) 8

(3) 5

(4) 4 ( )

www.misskoh.com

15.

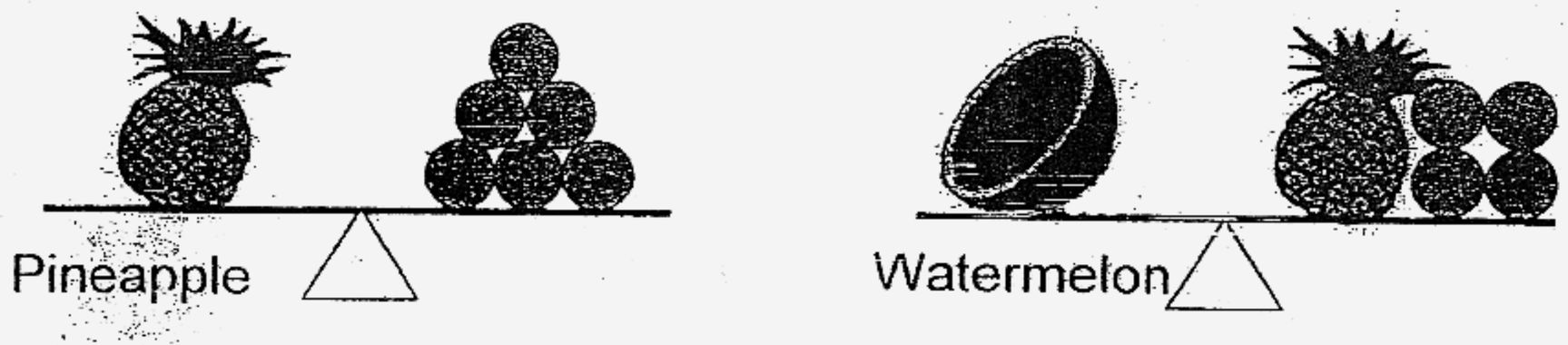

Look at the pictures below.

Each ● stands for 1 unit.

The mass of the watermelon is _____units.

(1) 6

(2) 2

(3) 10

(4) 4

( )

16. Kelly has 3 blouses that are red, blue and green.
She also has 2 skirts that are black and white.
Each blouse can be worn with any of the skirts.
How many different outfits can she have?

(1) 1

(2) 5

(3) 3

(4) 6

( )

www.misskoh.com

17.

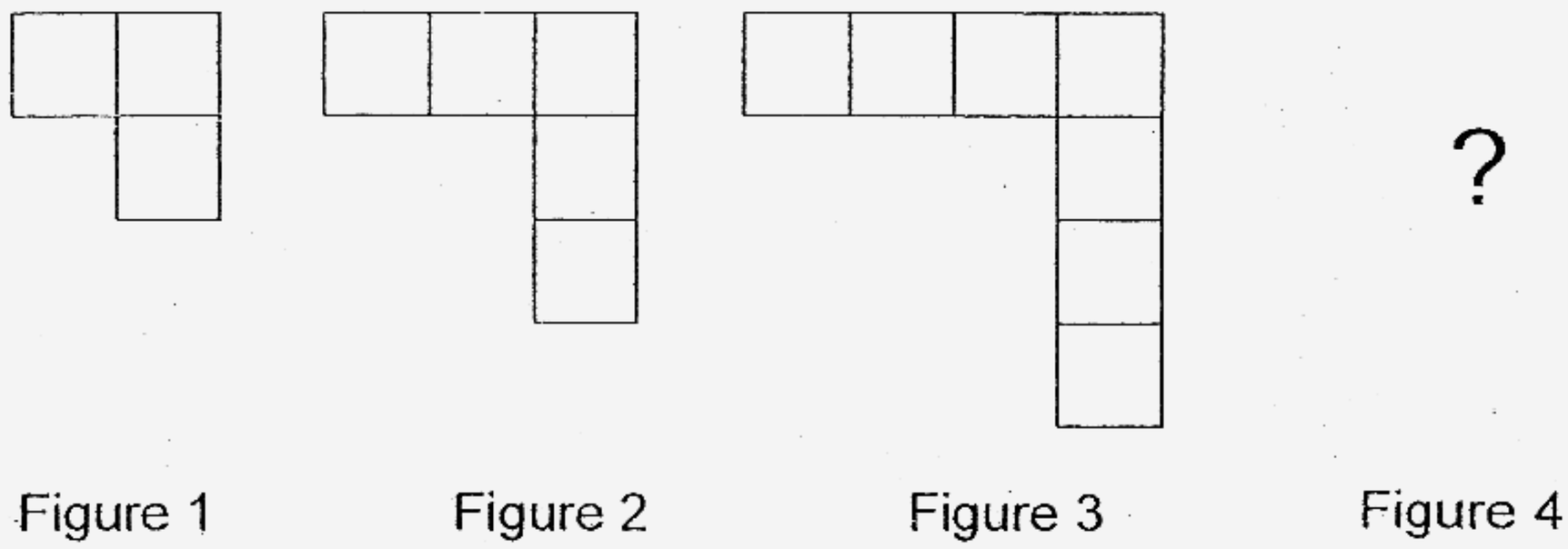

Look at the figures below.

How many of these 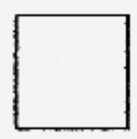 are needed to build Figure 4?

(1) 5

(2) 2

(3) 7

(4) 9 ( )

18. Some children are standing in a straight line.
Tim is the 5th boy from the left and the 6th boy from the right.
How many children are there in the line?

(1) 5

(2) 6

(3) 10

(4) 11 ( )

www.misskoh.com

19. Mark is taller than Sam.
Sam is taller than John.
Peter is taller than Sam but shorter than Mark.
Who is the tallest?

(1) Mark

(2) Sam

(3) John

(4) Peter

( )

20. Gabriel has 8 toy guns.
If he wants to put all his toy guns equally into as many boxes as possible, how many boxes will he have?

(1) 1

(2) 2

(3) 8

(4) 10

( )

www.misskoh.com

Section B: Open-ended Questions (20 x 2 marks)

Do the following sums carefully.

21. Write the following numerals in words.

(a) 45 = _____

(b) 69 = _____

22.

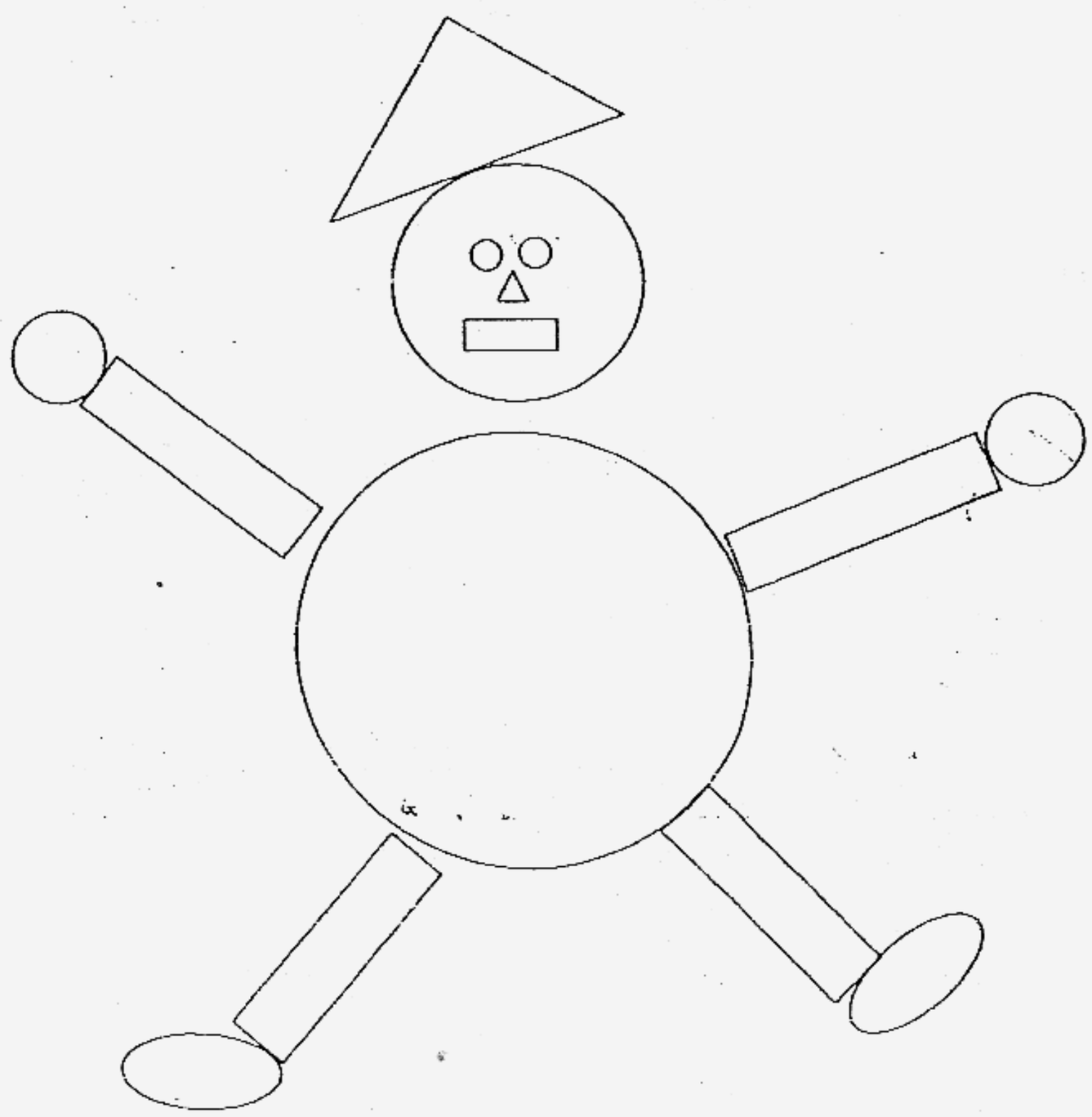

Look at the picture below.
How many circles are there?

There are _____ circles.

www.misskoh.com

23.

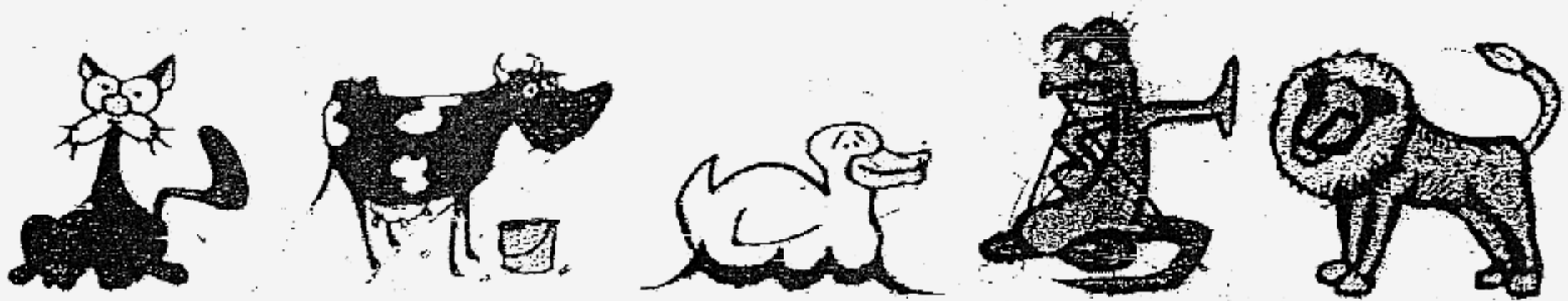

Circle the 5th animal from the right and cross out the 4th animal from the left.

24.

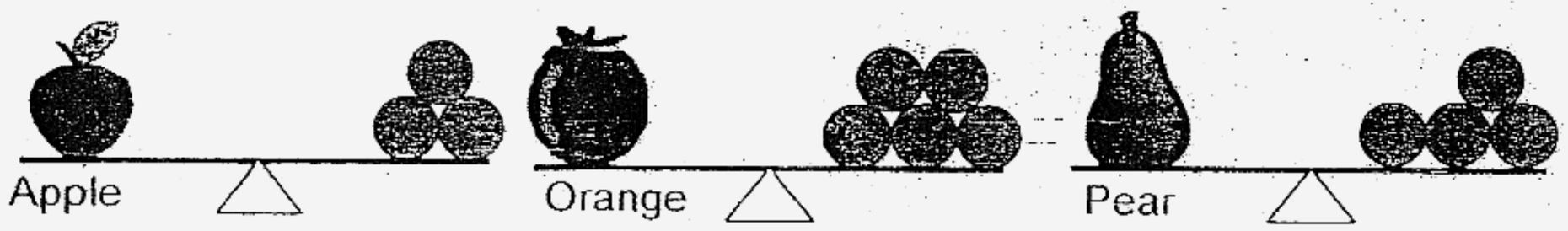

Look at the picture below.

Each ● stands for 1 unit.

The total mass of the apple, orange and pear is _____ units.

25. 65 comes just before _____ but just after _____.

www.misskoh.com

26.

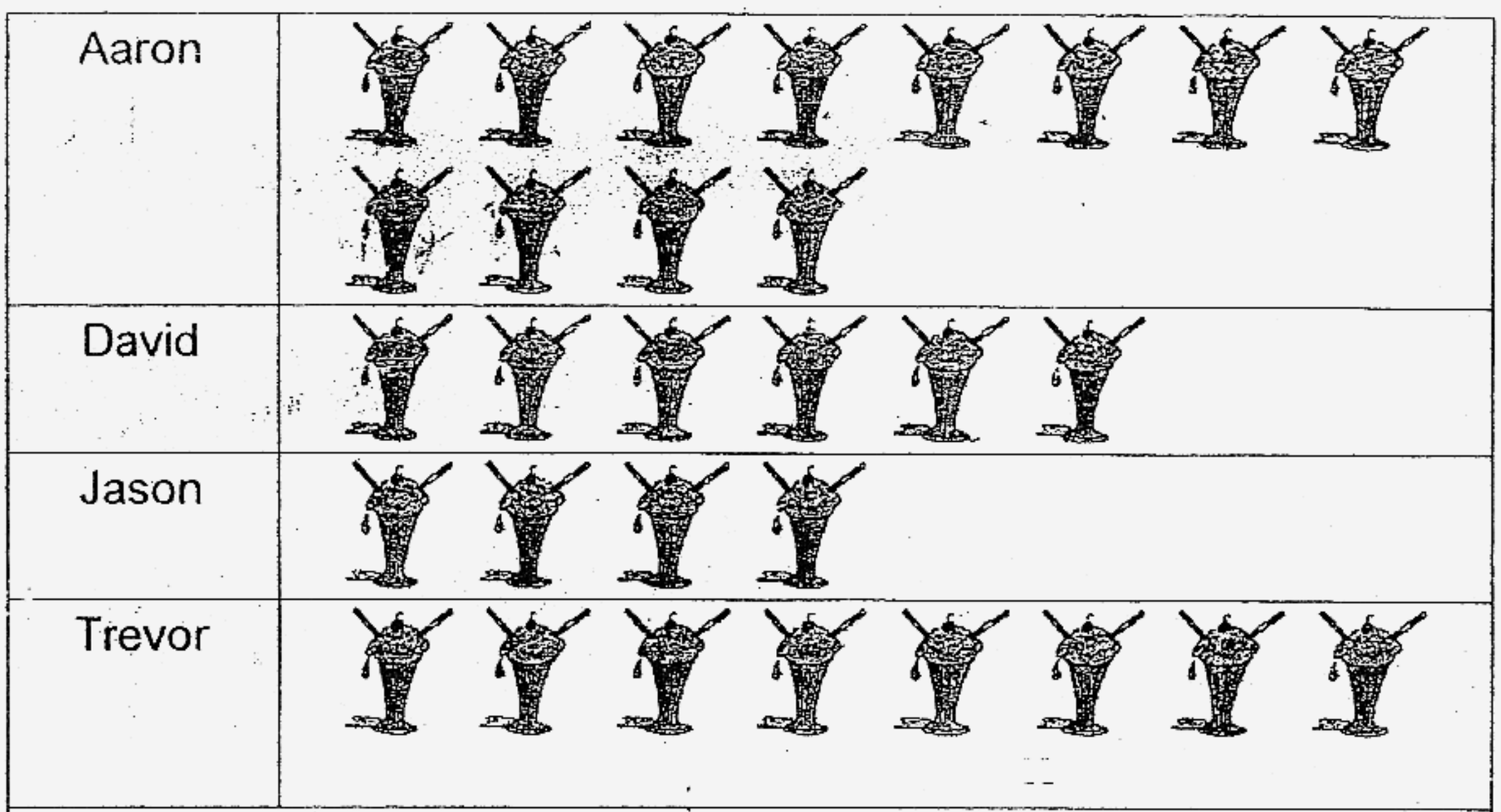

The picture graph below shows the number of milkshakes 4 boys have.

Each stands for 1 milkshake.

Who has 6 more milkshakes than David?

_____ has 6 more milkshakes than David.

27.

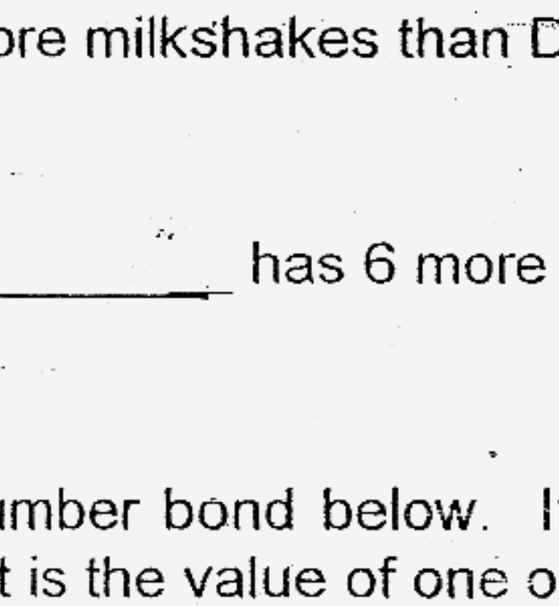

Look at the number bond below. If all the missing numbers are the same, what is the value of one of the missing numbers?

The missing number is _____.

www.misskoh.com

28.

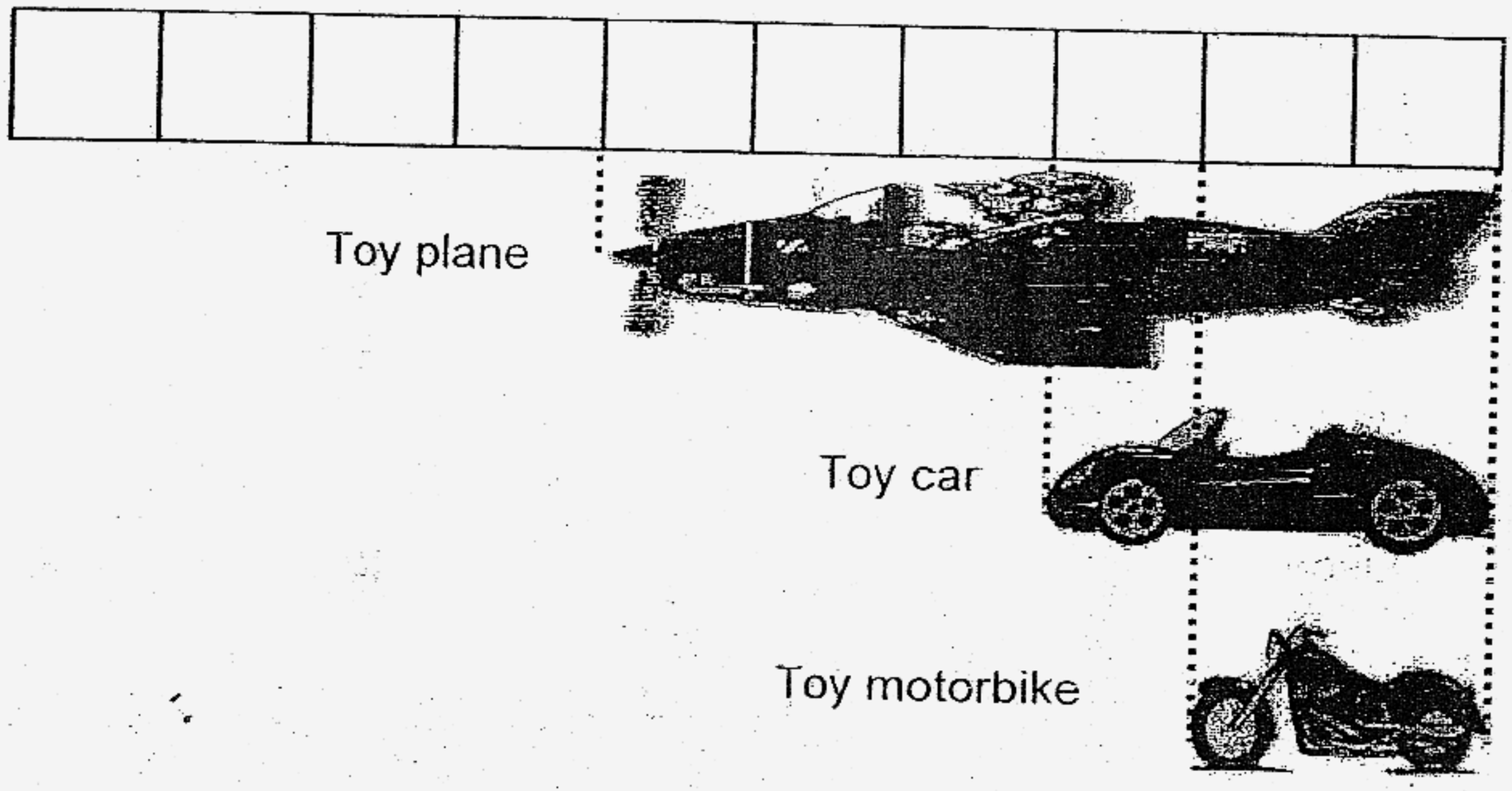

Look at the picture below.

Each 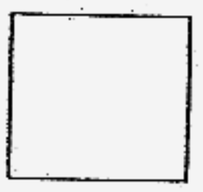 stands for 1 unit.

The total length of the toy _____ and toy _____ is 9 units long.

www.misskoh.com

29.

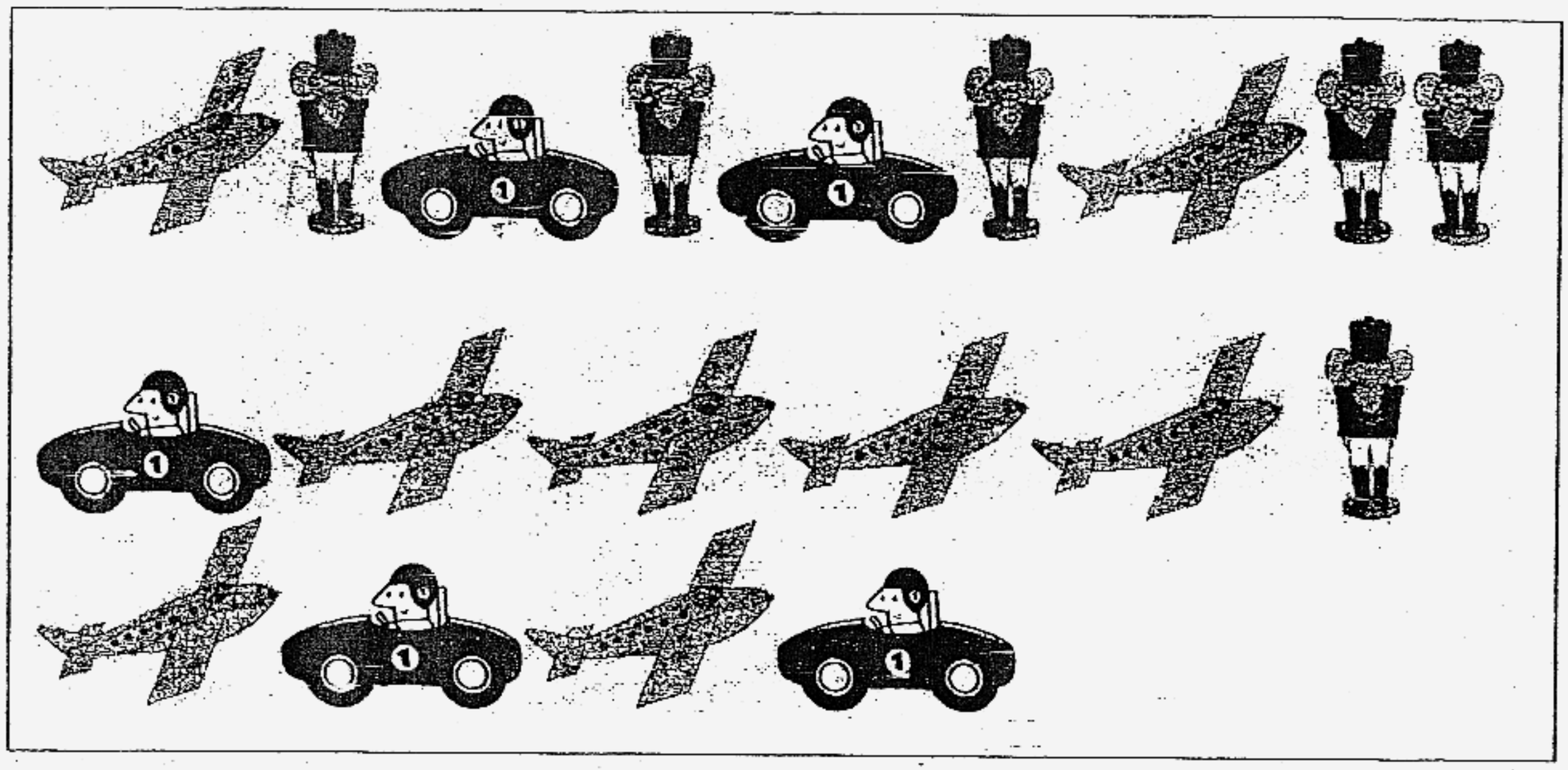

The box below shows the number of toys Shaun has.

Count the number of toys and complete the graph below by drawing triangles in the space provided below.

Toy Soldier	Toy Plane	Toy Car

Each △ stands for 1 toy.

www.misskoh.com

30.

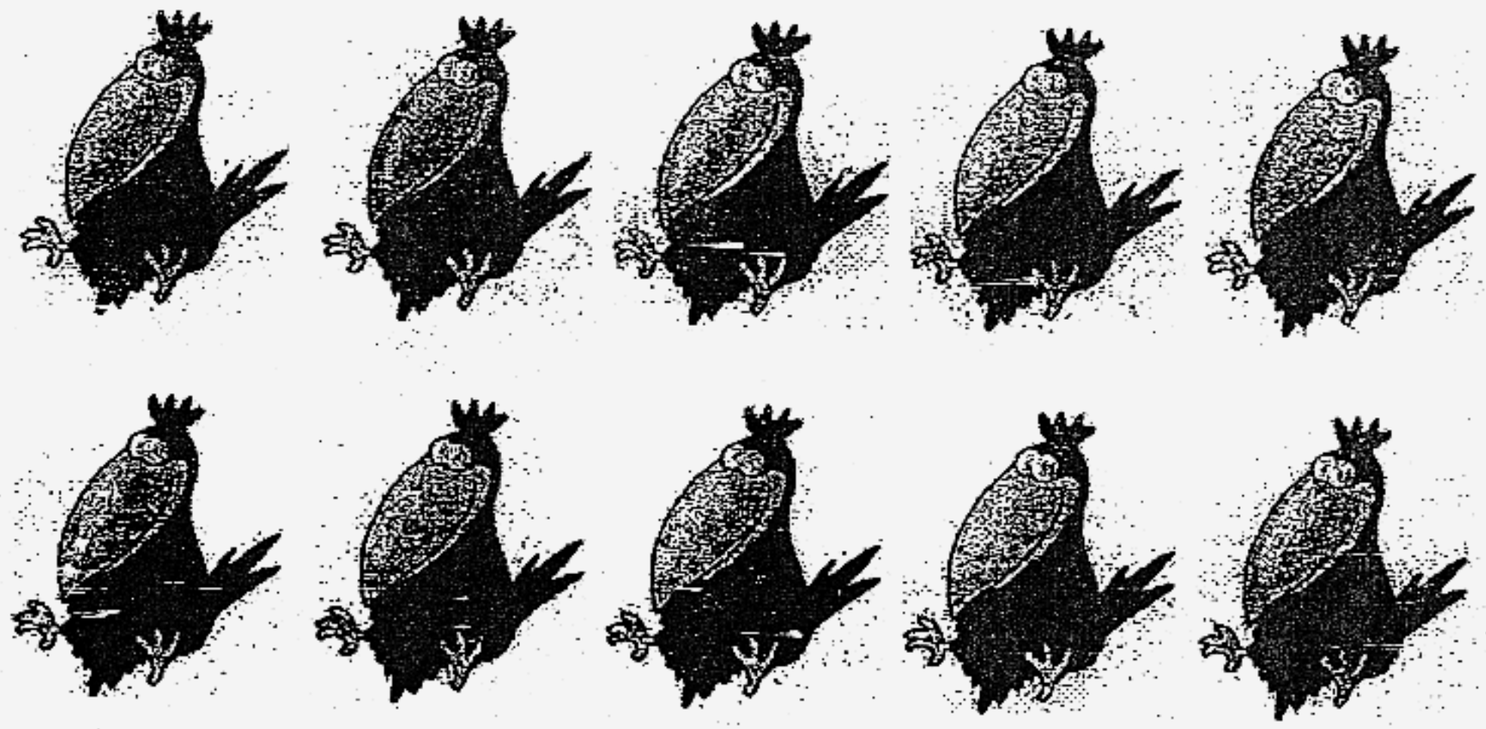

How many legs do these birds have?

There are _____ many legs altogether.

31.

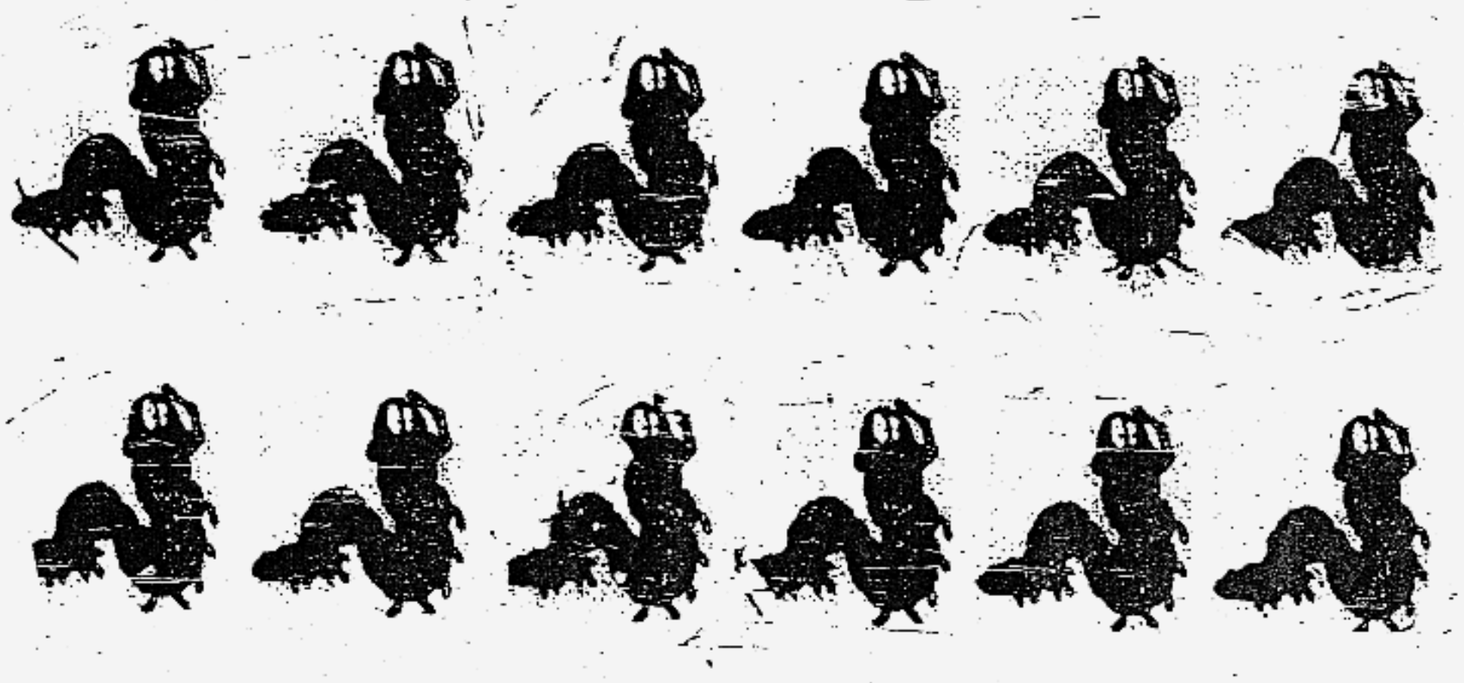

Circle the caterpillars to make 4 equal groups.

www.misskoh.com

32.

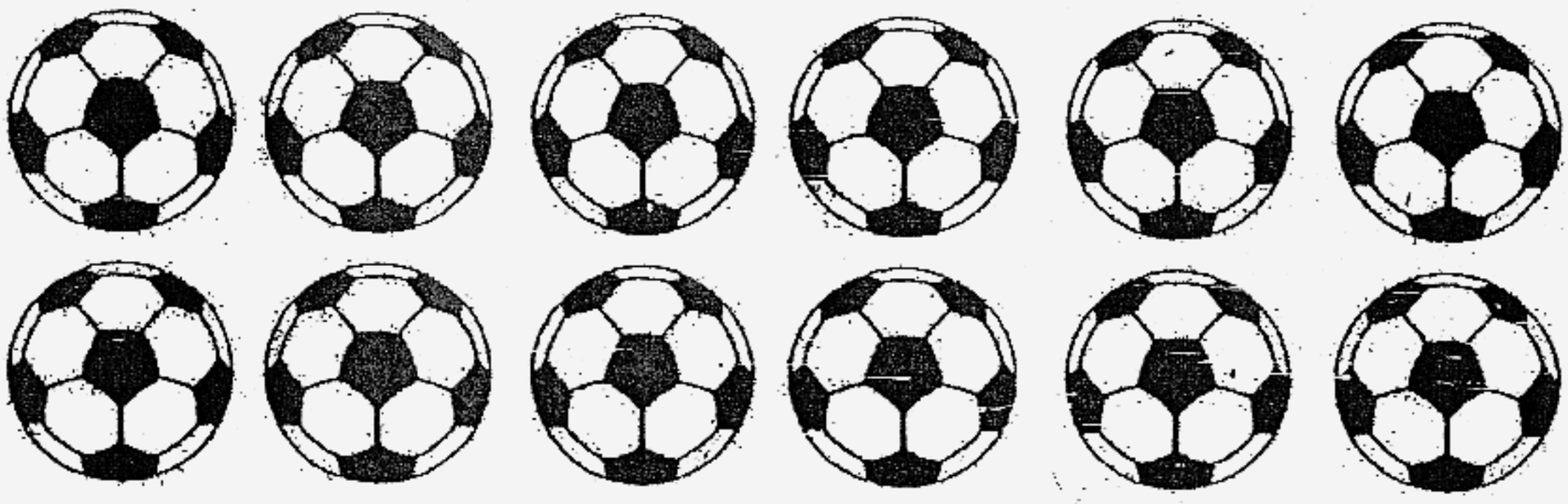

Tom has 12 balls. He divides them equally among his 3 friends. How many balls will each friend get?

Each friend will get _____ balls.

33.

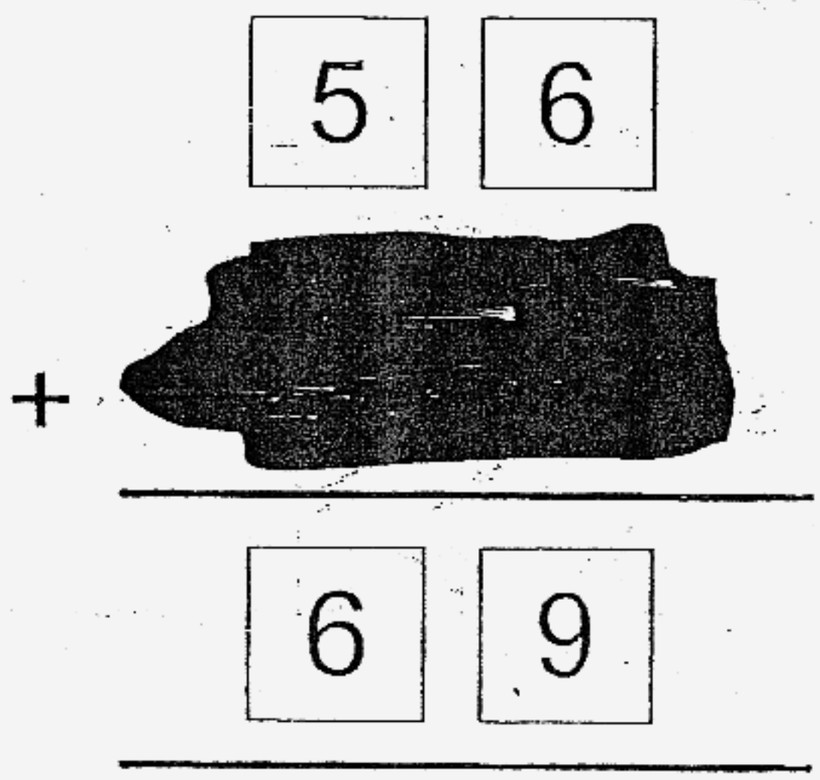

Gavin spilled some ink on one of the questions in his workbook. Find the missing number.

The missing number is _____.

www.misskoh.com

34. The table below shows the number of coupons that 4 women collected over 2 weeks.
Who collected the least number of coupons over 2 weeks?

	Week 1	Week 2
Mrs. Wong	13	15
Mrs. Lee	20	9
Mrs. Chang	18	13
Mrs. Tan	22	5

_____ collected the least number of coupons.

35.

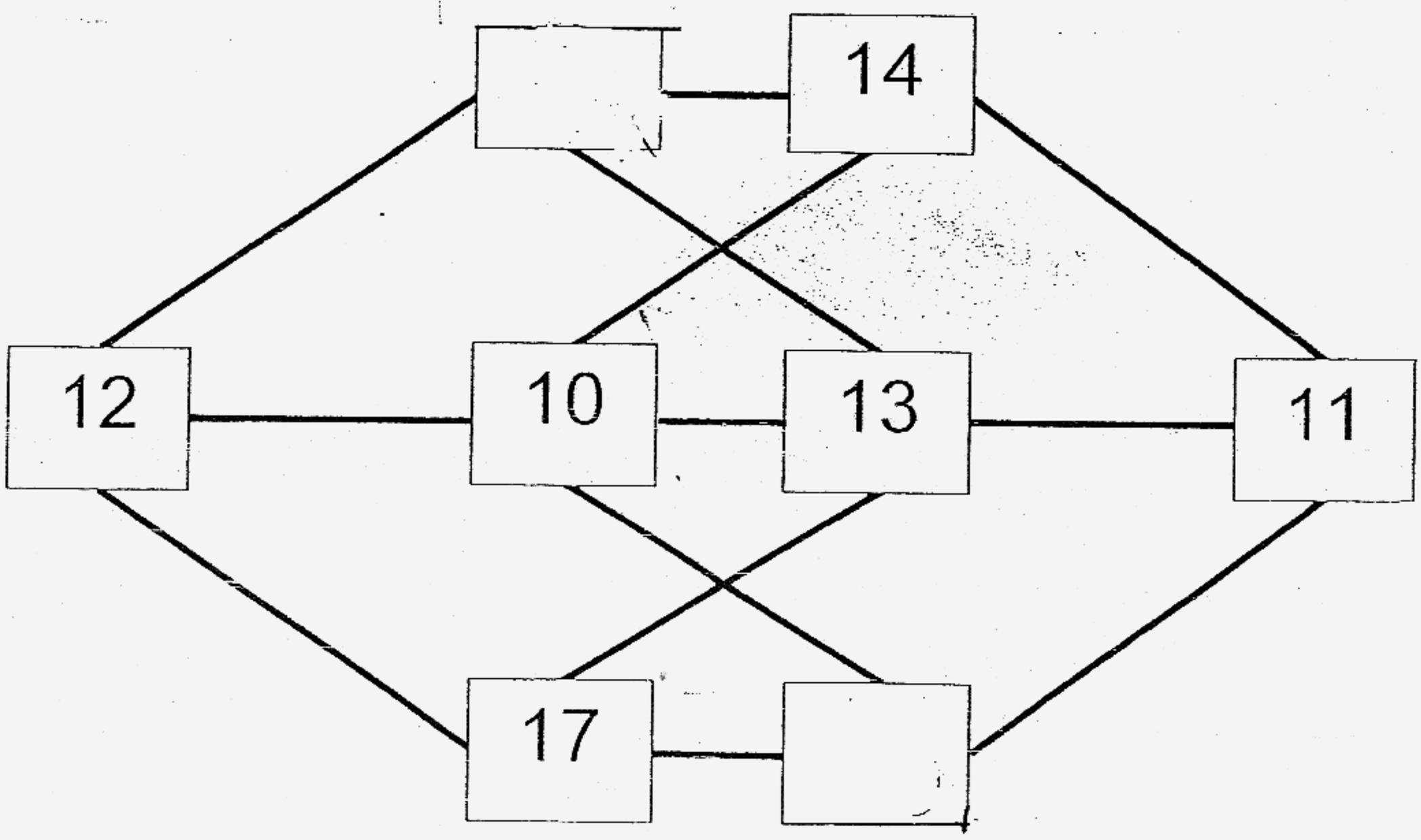

Titus was asked to arrange the numbers 10 to 17 in the squares below such that no two consecutive numbers (such as 10 and 11, 13 and 14) are connected by a line. Help him figure out the answers and fill in the boxes below.

www.misskoh.com

36. Timothy read 2 story books in Week 1.
He read 4 story books in Week 2 and 6 story books in Week 3.
If the number of books he read followed a pattern, how many story books would he read in Week 5?

He would read _____ story books in Week 5.

37.

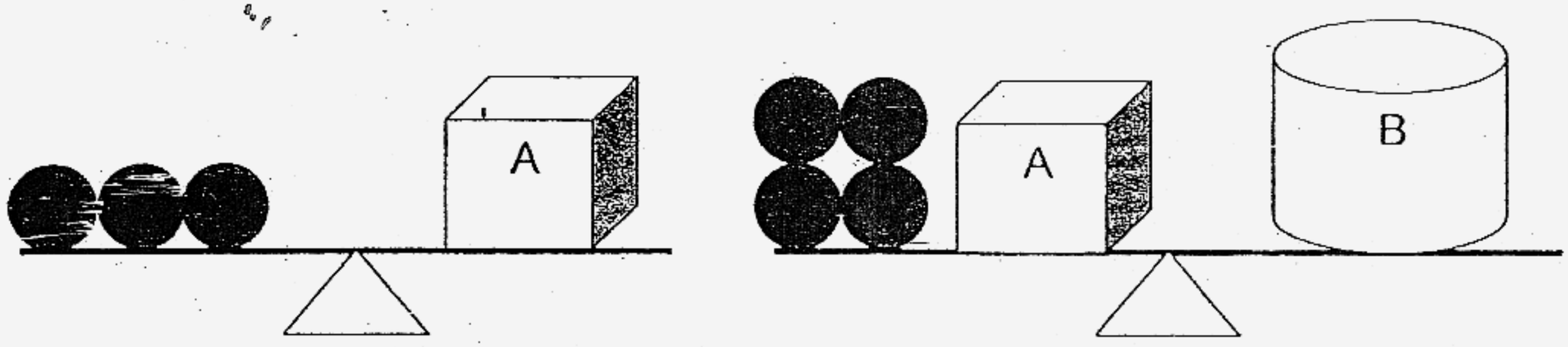

Look at the pictures below. What is the mass of object B?

Each ● stands for 1 unit.

The mass of object B is _____ units.

www.misskoh.com

38.

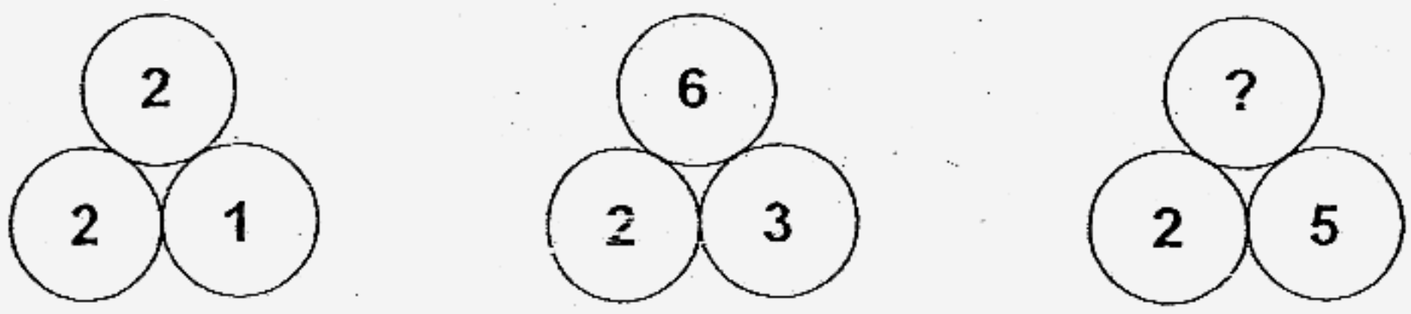

Study the pattern carefully. Find the missing number.

The missing number is _____.

39.

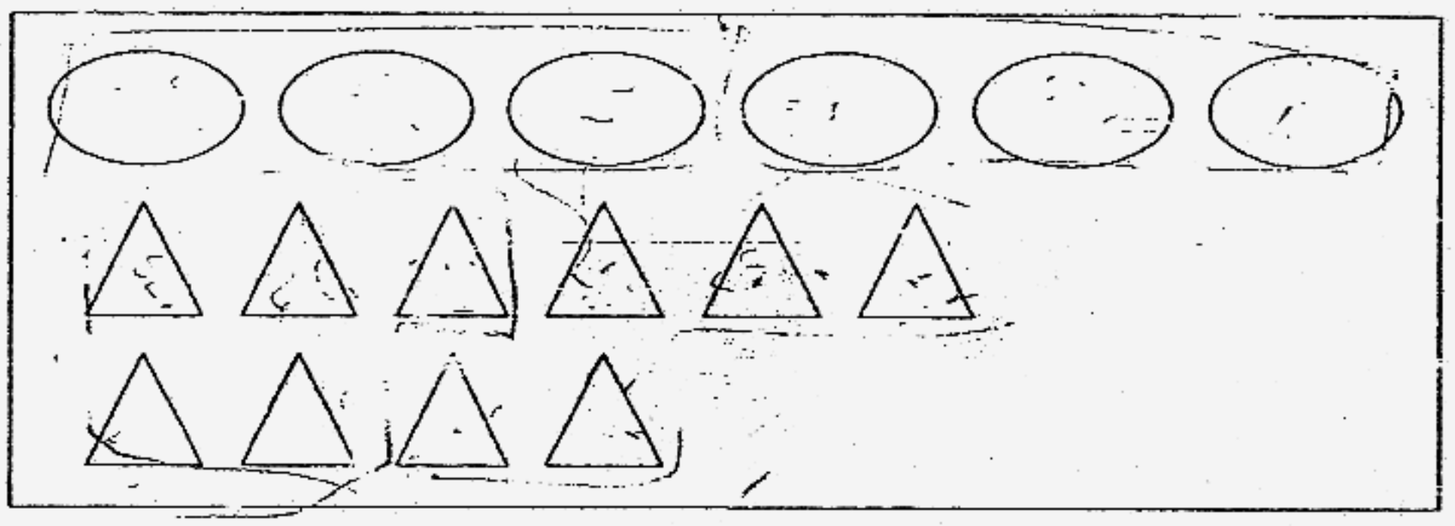

Alan has 6 ovals and 10 triangles.

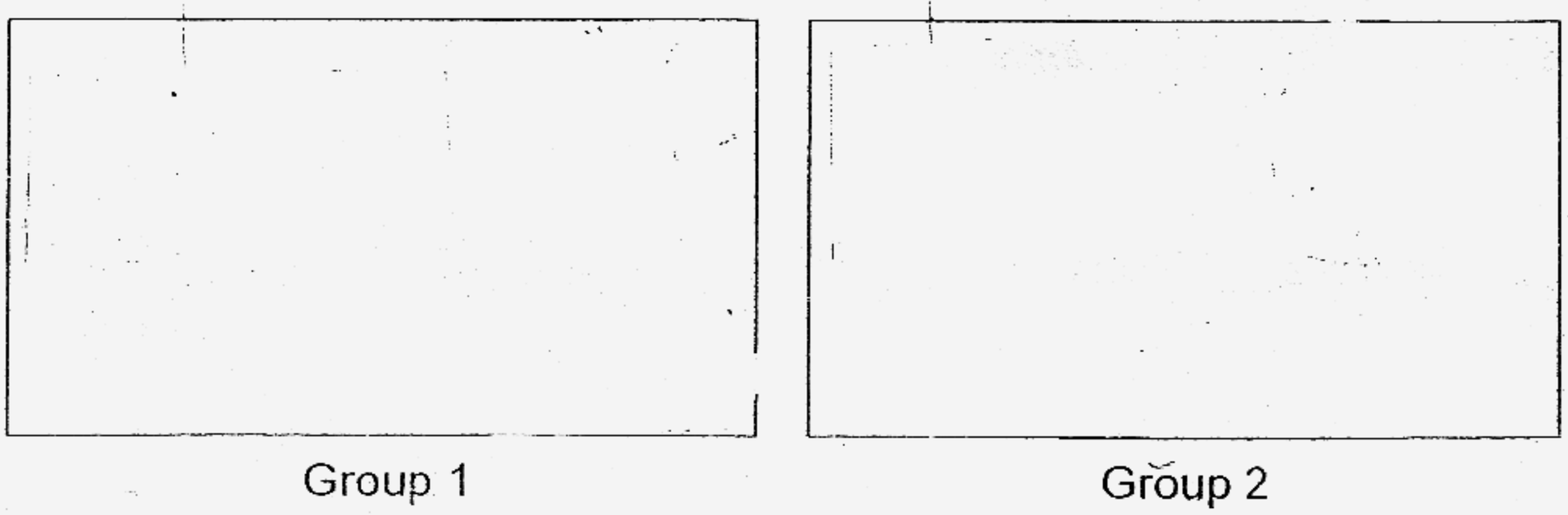

If each group contains an equal number of each type of shape, draw the number of shapes in each group.

There are _____ ovals and _____ triangles in each group.

www.misskoh.com

40.

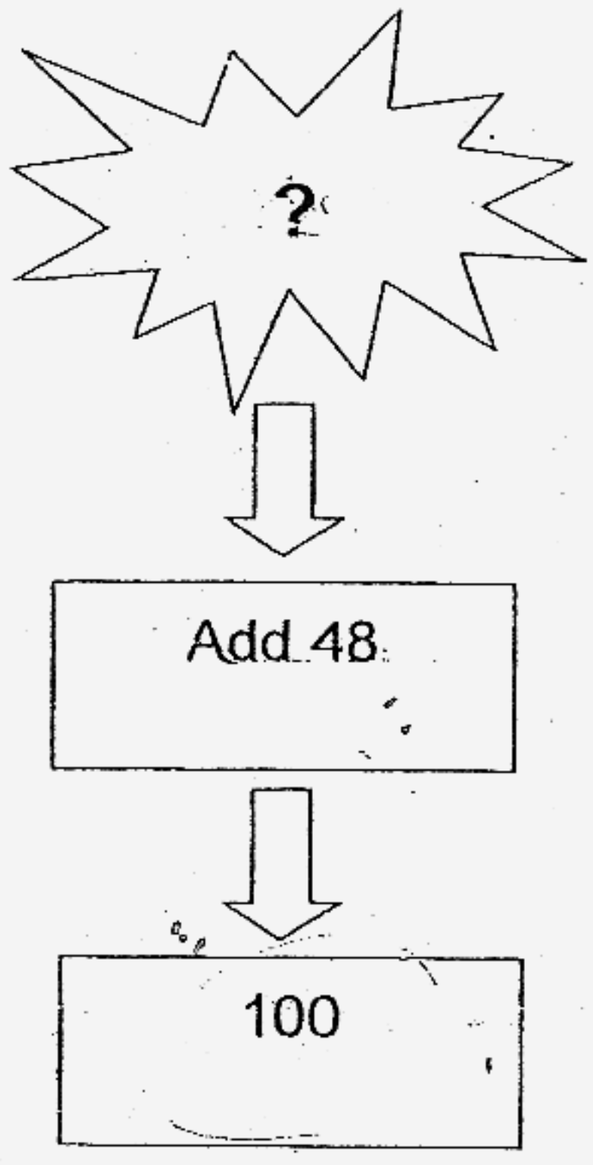

Find the missing number.

The missing number is _____.

Please turn over to the next page.

www.misskoh.com

Section C: Story Sums (5 x 4 marks)

Complete the following questions.
All workings must be clearly shown in the spaces provided.

41.

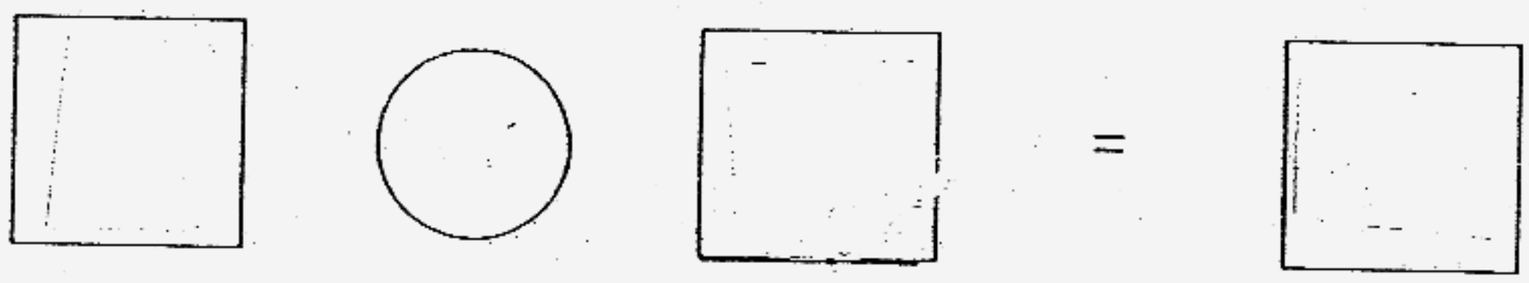

Zach bought 18 burgers. Joshua bought 25 burgers.
    How many burgers did they buy altogether?

They bought _____ burgers altogether.

42.

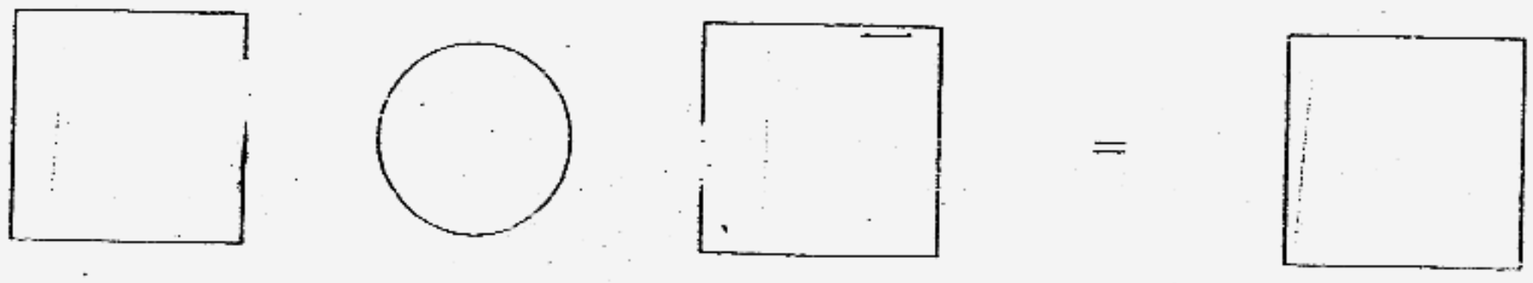

Mrs. Tan bought 30 eggs. She cooked some eggs for a party.
    She had 19 eggs left. How many eggs did she use?

She used _____ eggs.

www.misskoh.com

43.

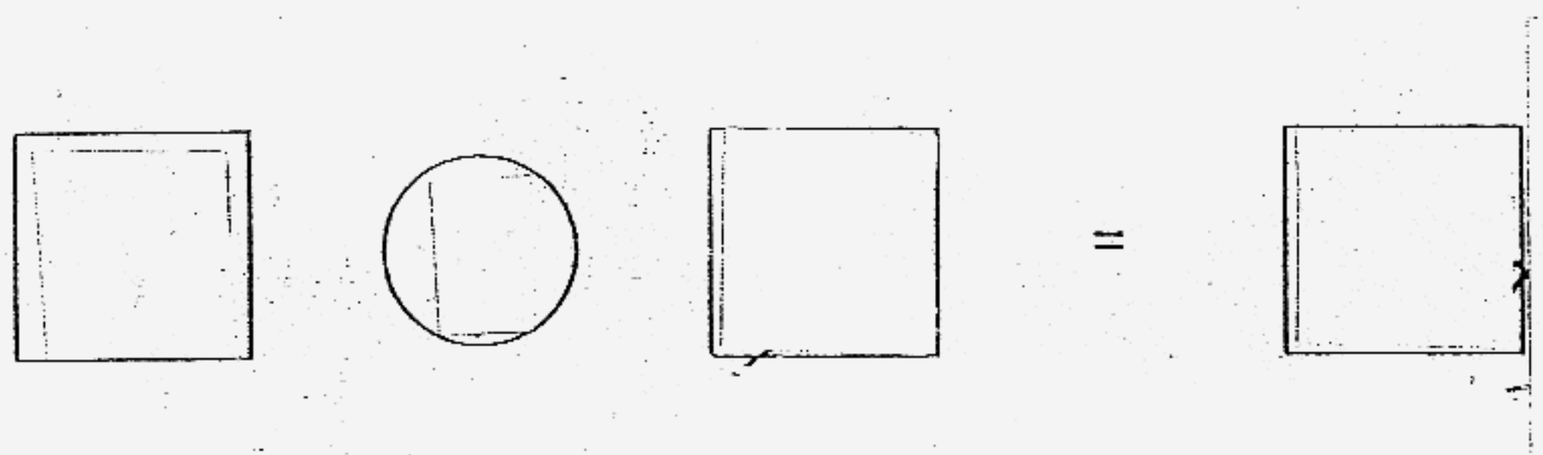

Max scored 69 marks for his English test. He scored 14 marks less than Derek. How many marks did Derek score for his English test?

Derek scored _____ marks.

44.

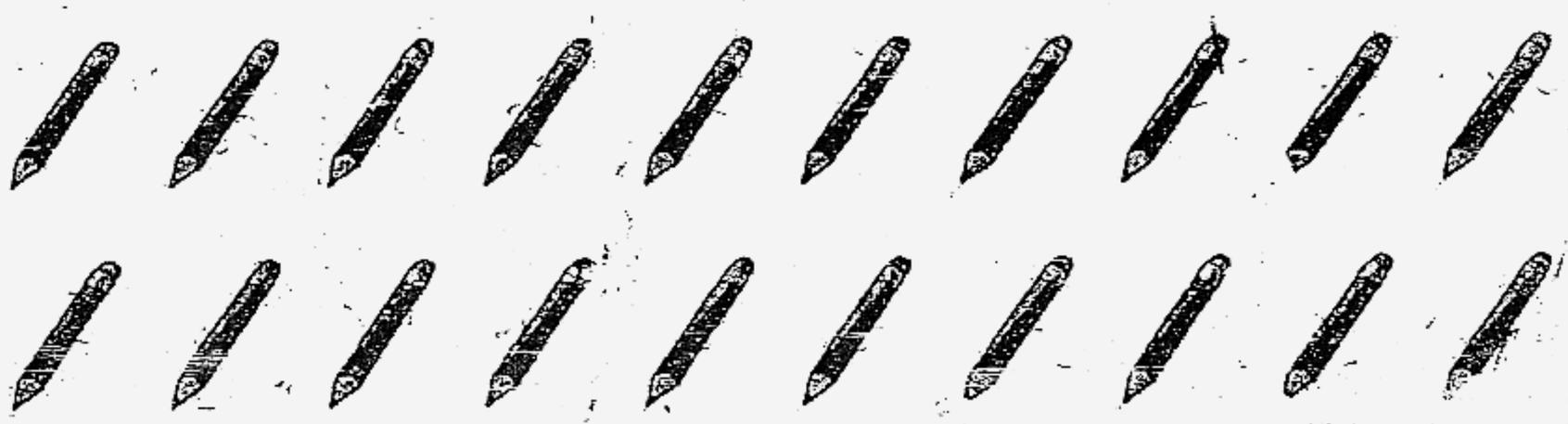

Bernard shares 20 pencils equally with his 4 brothers.
How many pencils will each brother receive?
Circle the pencils to show the number of pencils each brother receives.

Each brother will receive _____ pencils.

www.misskoh.com

45.

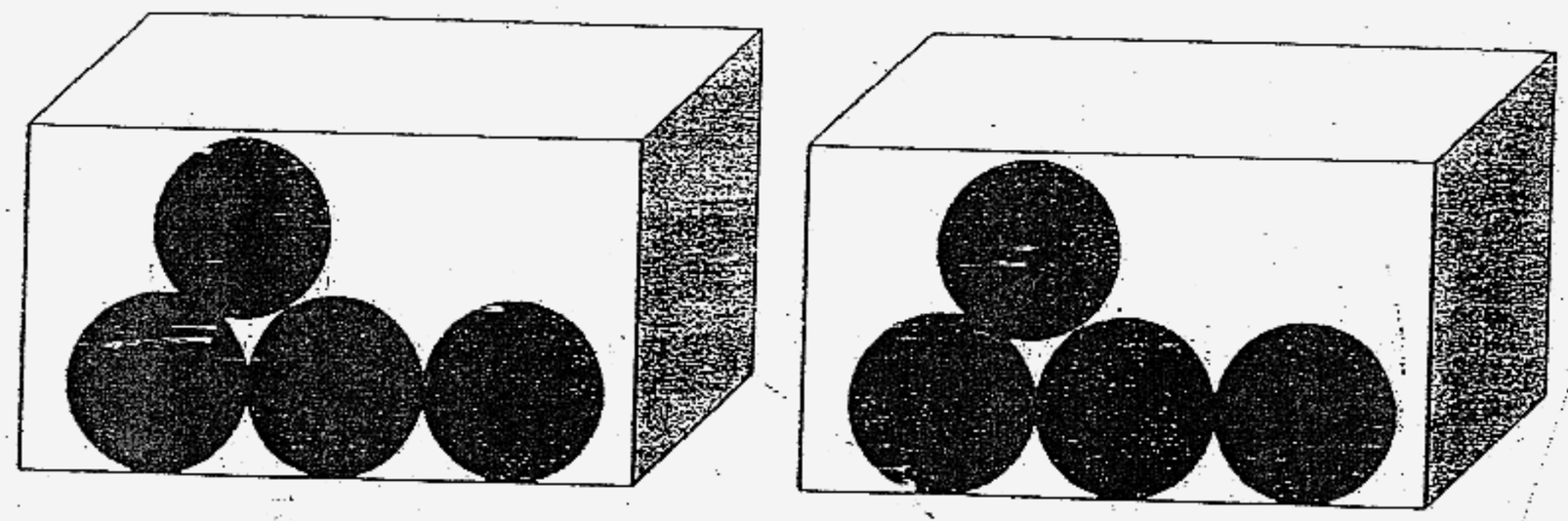

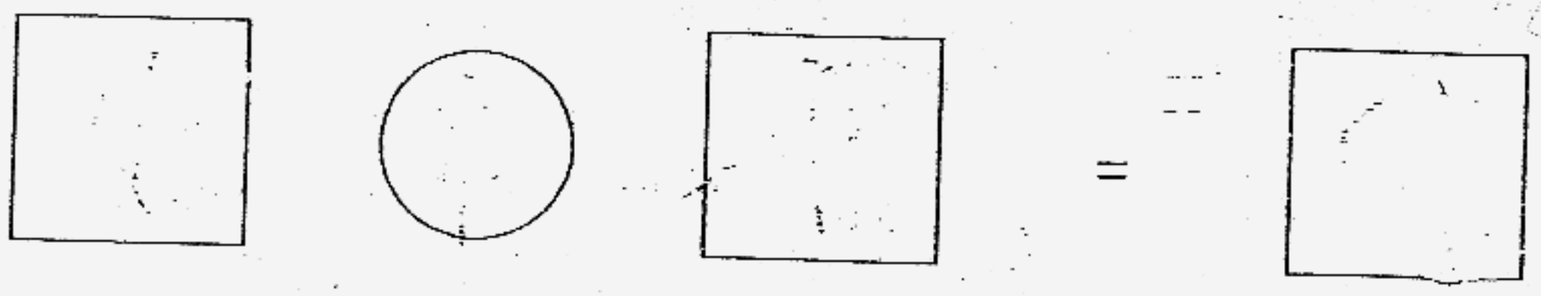

There are 4 balls in a box.
How many balls are there in 2 boxes altogether?

There are _____ balls in 2 boxes.

END OF PAPER

☺ *Please check your work.* ☺

www.misskoh.com

CATHOLIC HIGH PRIMARY SCHOOL - PRIMARY 1 MATHEMATICS 2007
SEMESTRAL ASSESSMENT (2)

1. 4
2. 2
3. 2
4. 3
5. 1
6. 4
7. 3
8. 3
9. 4
10. 2
11. 4
12. 1
13. 4
14. 4
15. 3
16. 4
17. 4
18. 3
19. 1
20. 3
21. a) forty-five b) sixty-nine
22. 6
23. ○№№×№
24. 12
25. 66, 64
26. Aaron
27. 4
28. car, plane
29. Toy plane: △△△△△△△△
Toy Car: △△△△△

30) 20
31) ☆ ☆ ☆ ☆ ☆ ☆
☆ ☆ ☆ ☆ ☆ ☆
32) 4
33) 13
34) Mrs Tan
35) 16, 15
36) 10
37) 7
38) 10
39) △△△△△ △△△△△
○○○ ○○○
There are 3 ovals and 5 triangles in each group.
40) 52

www.misskoh.com

41) 18+25=43

The bought 43 burgers altogether.

42) 30-19=11

She used 11 eggs.

43) 69+14=83

Derek scored 83 marks.

44) 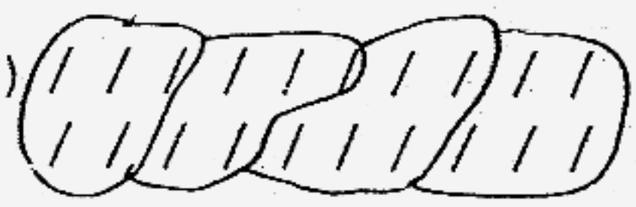

Each brother will receive 4 pencils.

45) 4+4=8

There are 8 balls in 2 boxes.

www.misskoh.com