ROSYTH SCHOOL
SECOND SEMESTRAL ASSESSMENT, 2005
MATHEMATICS
PRIMARY 1

Marks 100

Name: _____

Class: Pr 1-____

TOTAL DURATION FOR THIS BOOKLET: 1 h 30 min

Register No. _____

Date: 26-10-2005 Parent's Signature: _____

Instructions to Pupils:

1. Do not open this booklet until you are told to do so.
2. Follow all instructions carefully.
3. **ANSWER ALL THE QUESTIONS.**
4. Check all answers carefully.

	Maximum	Marks Obtained
Section A	**84**	
Section B	**16**	
Total	**100**	

* This paper consists of 17 pages altogether.

www.misskoh.com

Section A (42x2=84 marks)

Questions 1 to 42 carry 2 marks each. For each question, write your answers in the spaces provided.

1.

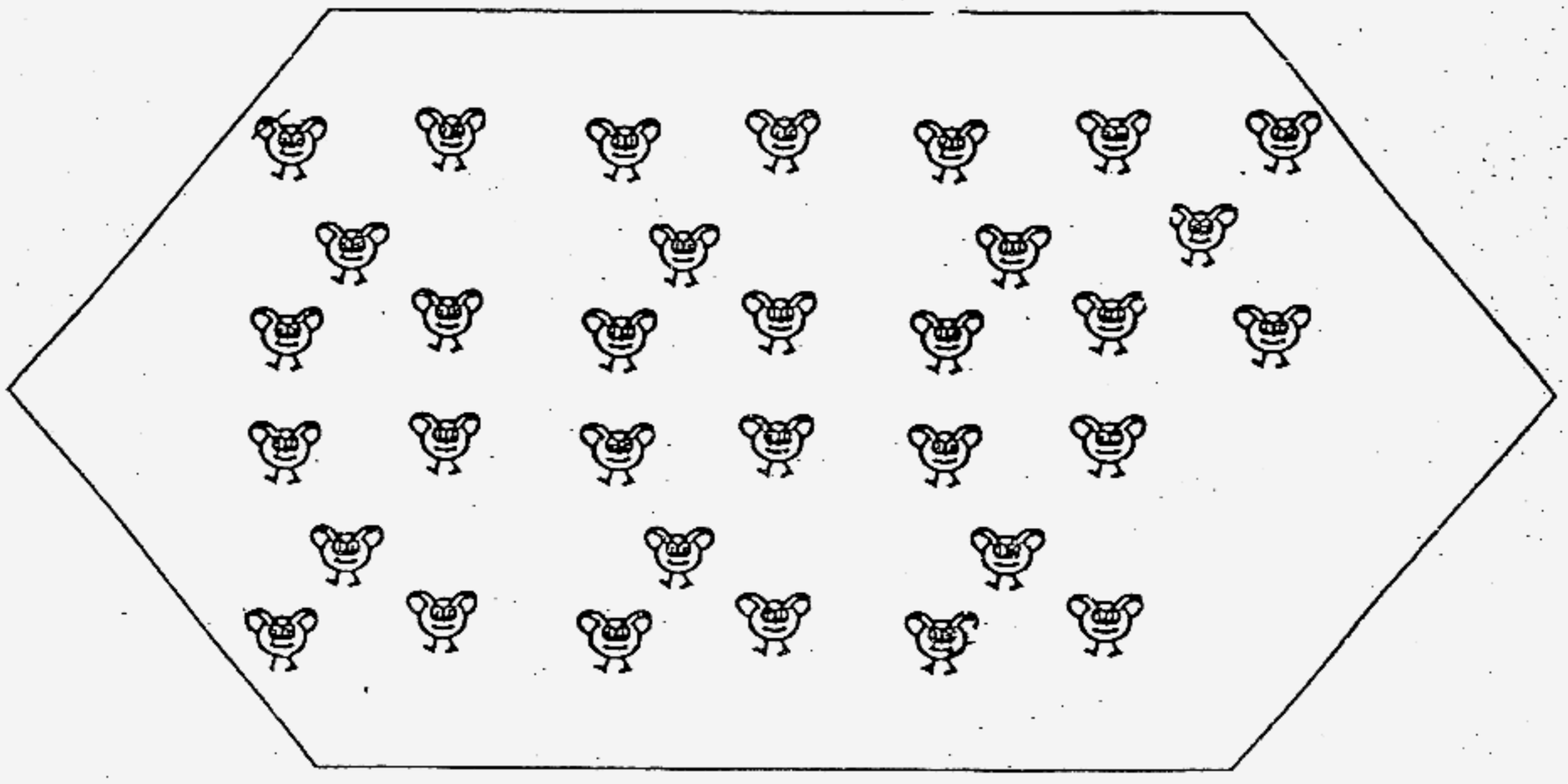

Ring the objects in groups of 10.
Then count and write the **total** number of objects in the box.

Answer: ☐

2. 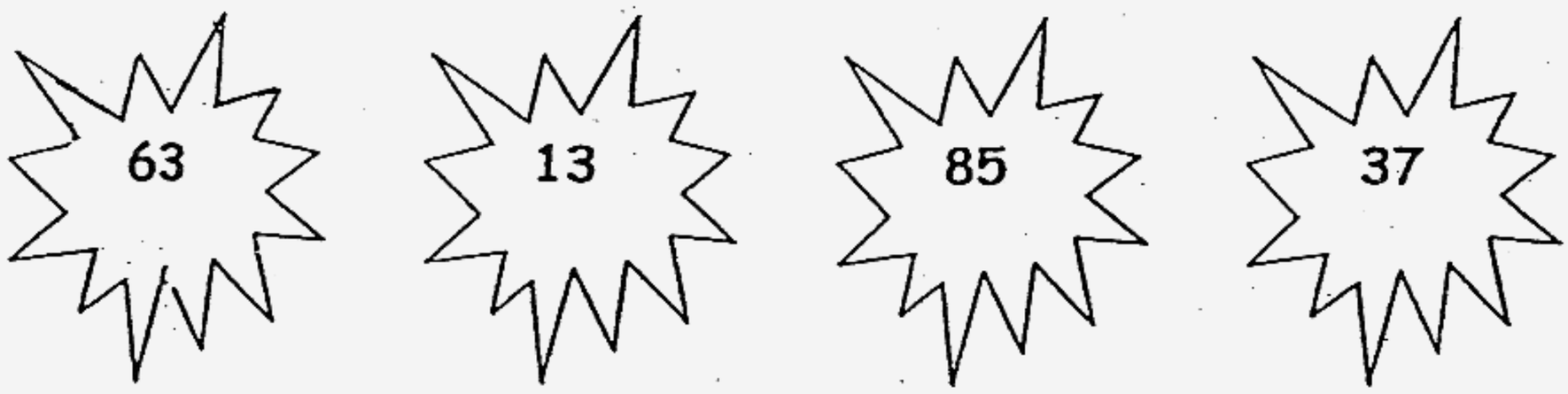

Rearrange the above numbers from the greatest to the smallest.

☐ ☐ ☐ ☐

Greatest

www.misskoh.com

3.

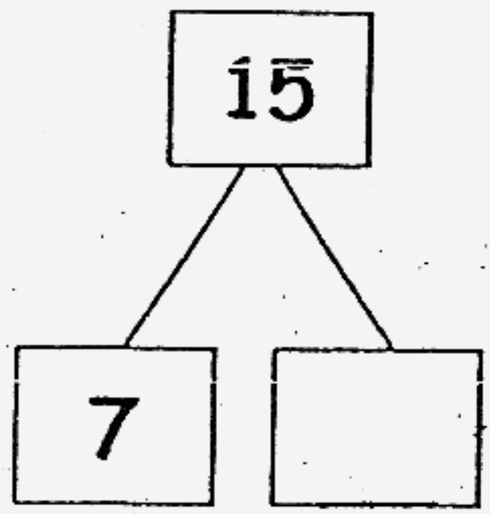

Complete the number bond.
Fill in the box with the correct answer.

4. Write the missing numbers in the 2 shapes to complete the number pattern.

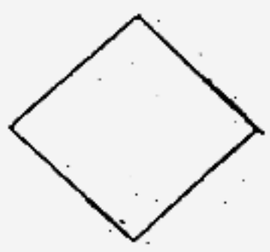
, 71, 73,
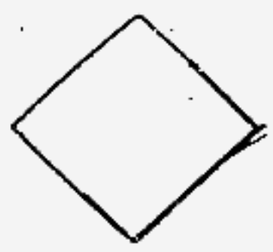
, 77, 79

5.

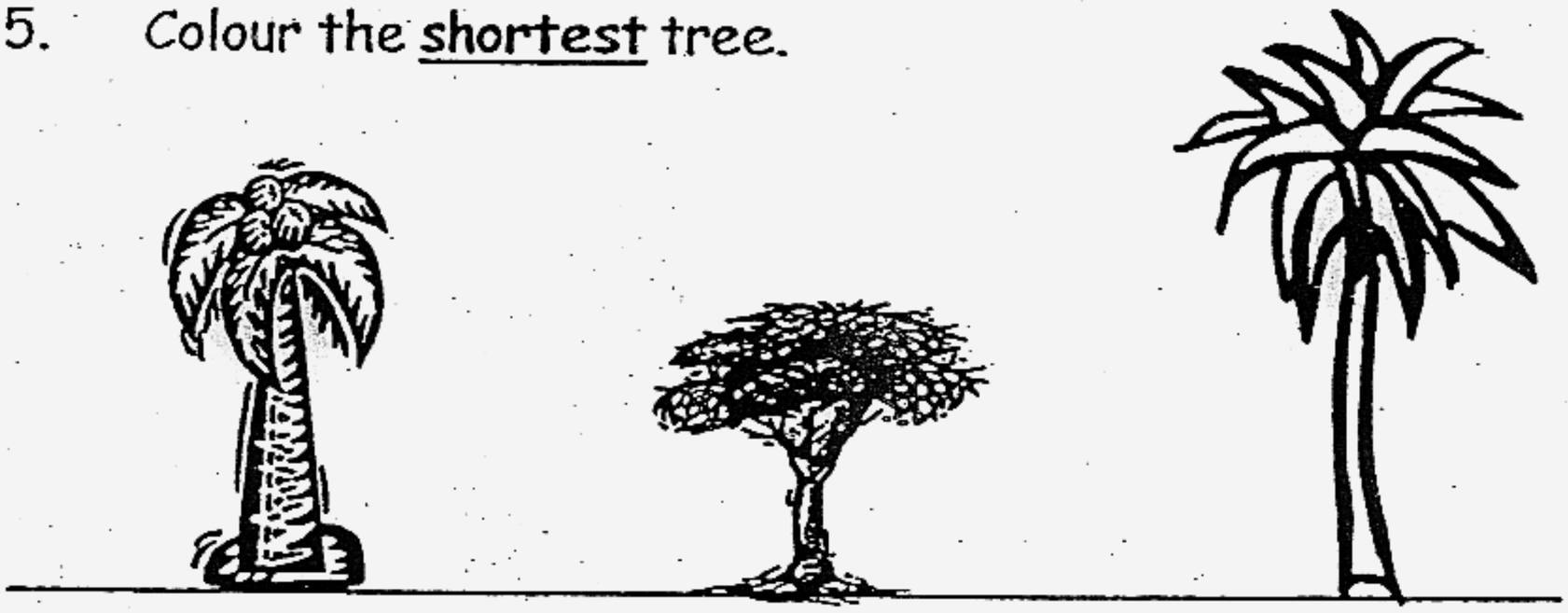

Colour the <u>shortest</u> tree.

6. 8 <u>more</u> than 40 is ☐

7. 78 + 3 = ☐

www.misskoh.com

8. 41 $\xrightarrow{-10}$ ☐ $\xrightarrow{-2}$ ☐

9.

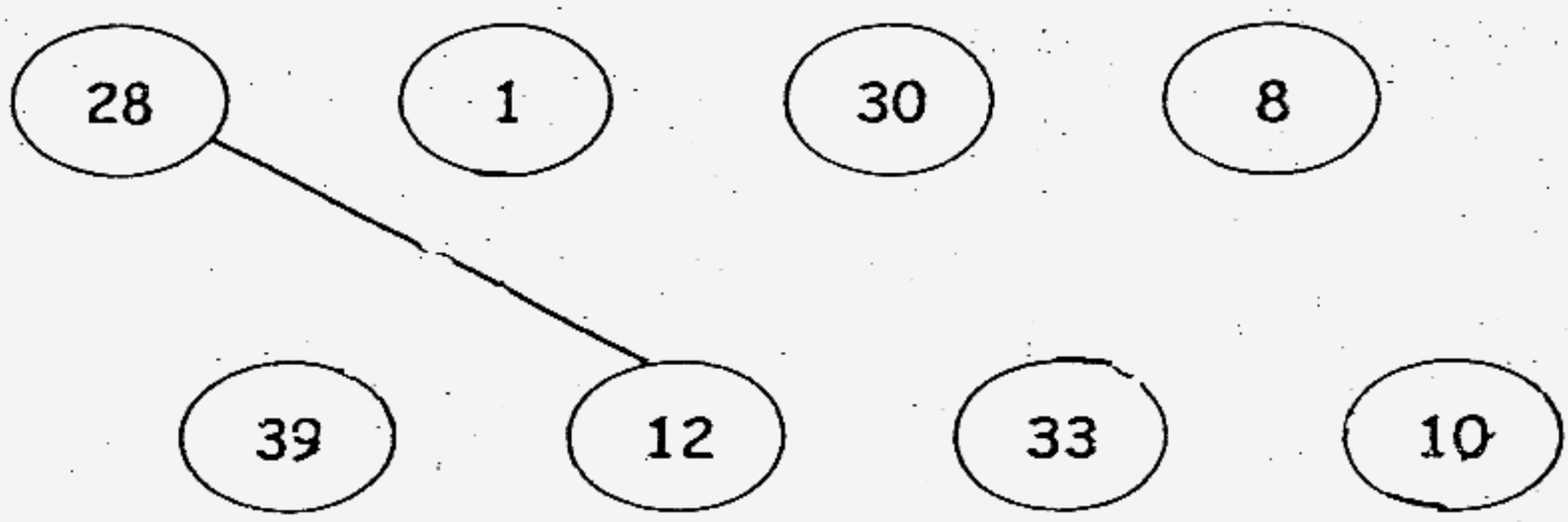

Match 2 <u>more</u> pairs of numbers that make 40.

10.

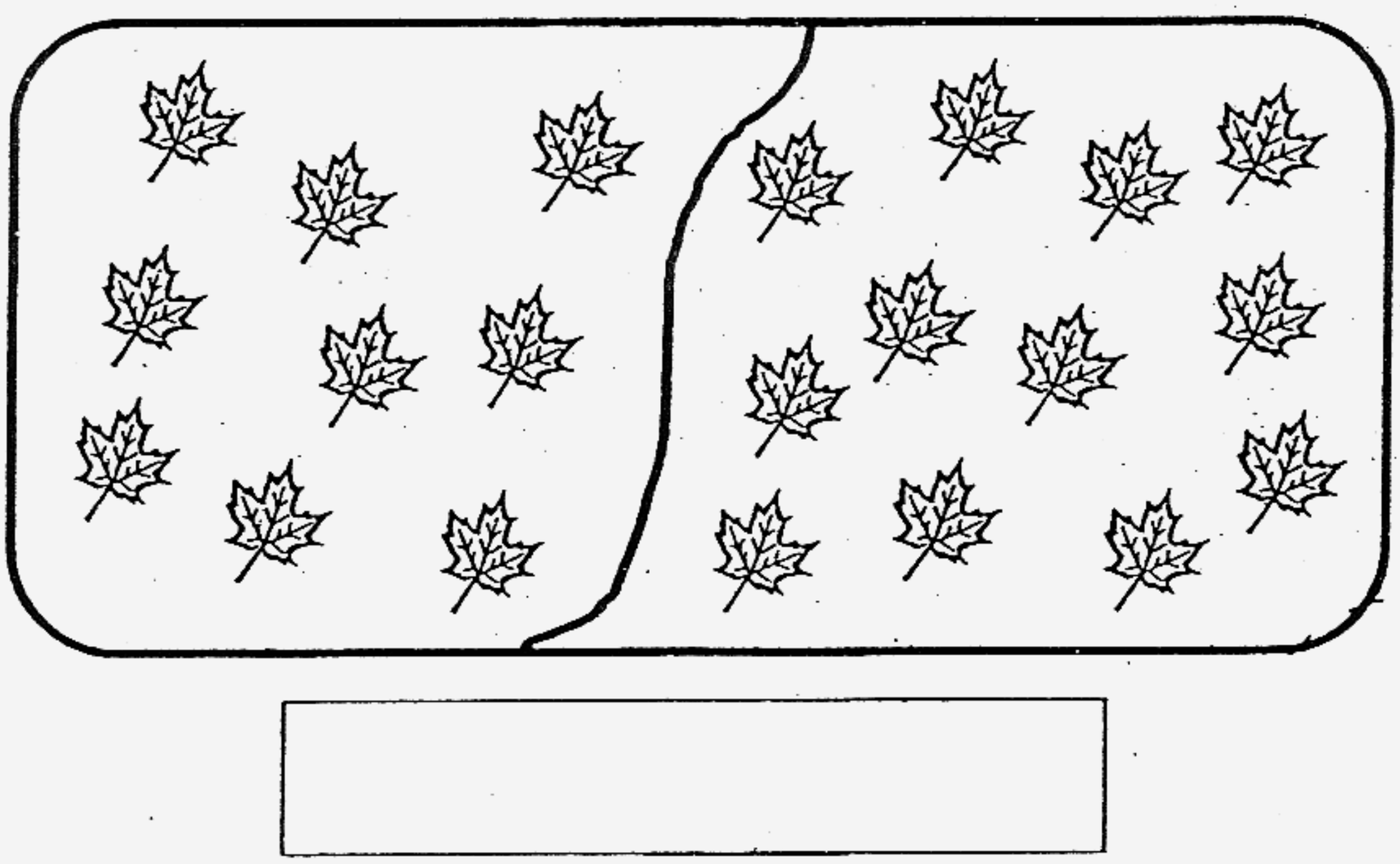

Look at the picture.
Write an <u>addition</u> sentence in the given box.

www.misskoh.com

11. 76 is 6 tens and ☐ ones

12. ☐ is 3 less than 42

13. 45 + 34 = ☐

14. 26 - 4 = ☐

15. Draw an apple in the 4th box.

☐ ☐ ☐ ☐ ☐ ☐

1st

www.misskoh.com

16.

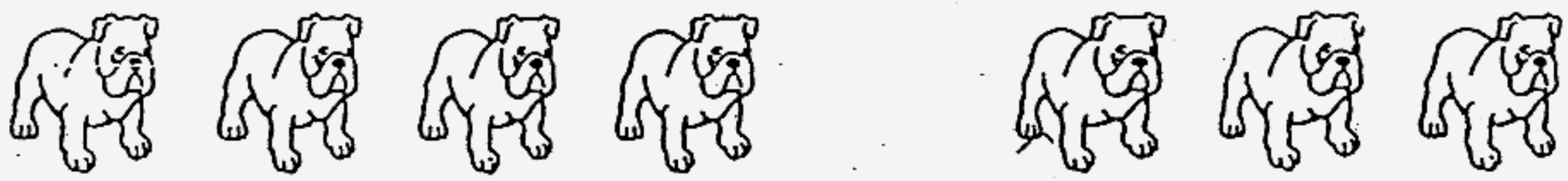

Colour the 4th dog from the **left**.

Left

17. Add the numbers.
Then write the correct answer in the box.

6 + 9 + 2 = ☐

18. Some children are standing in a line.

John is 7th from the **left** but 3rd from the **right**.

There are ☐ children in the line.

www.misskoh.com

19. Mother bought 25 strawberries.
She used 8 strawberries to bake a cake.
How many strawberries were not used?

[ ] strawberries were not used.

20.

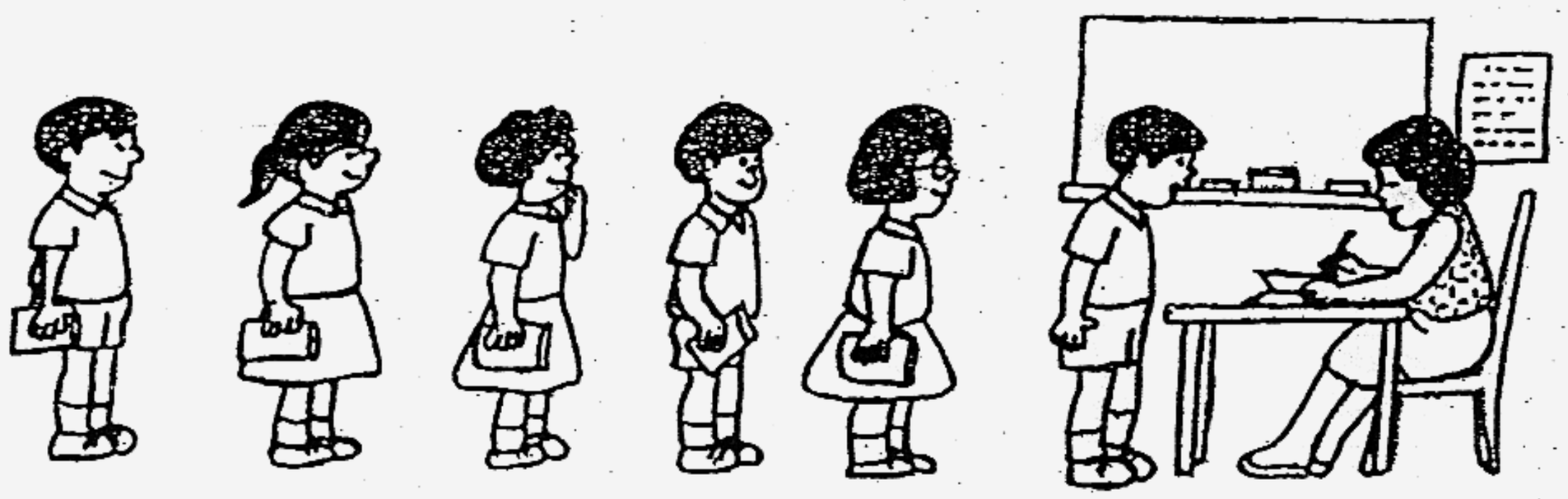

Look at the picture.
Miss Lim is marking her pupils' work.
Who is <u>third</u> in the line?

Ali Joy Devi Ravi Lucy Tom

[ ] is third in the line.

www.misskoh.com

21.

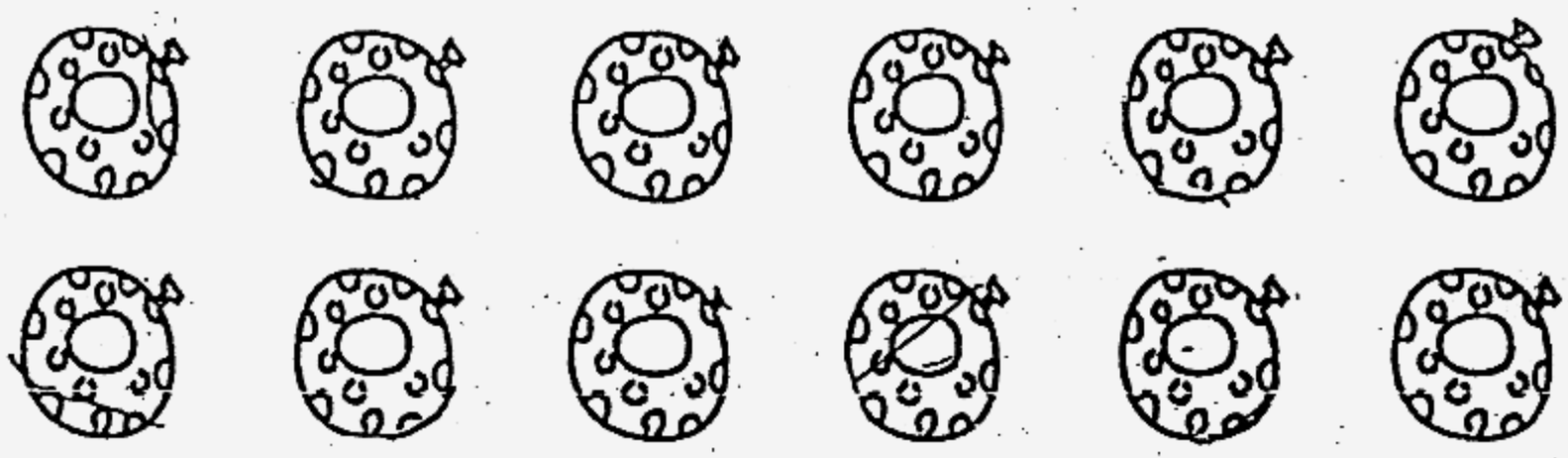

Ring the floats to get groups of 4 floats.

There are ☐ groups of 4 floats.

22.

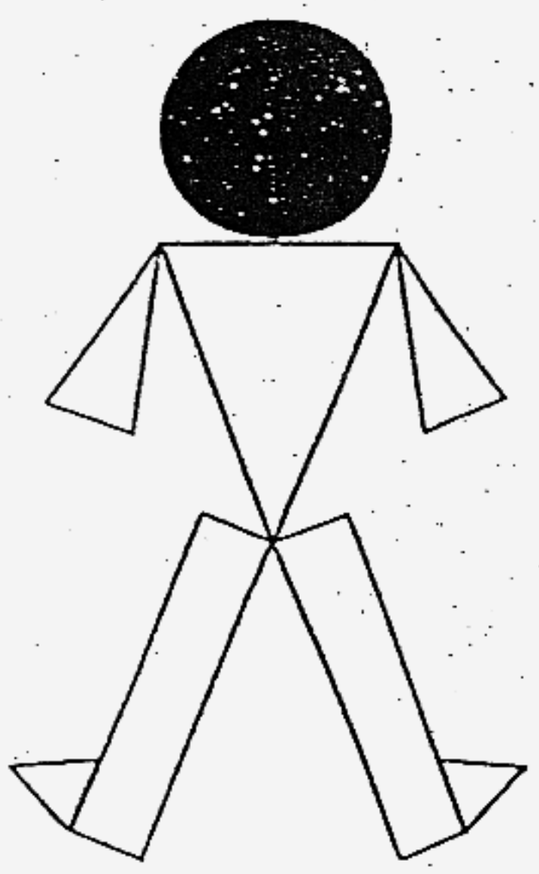

Name the shape of the shaded part.

The shape of the shaded part is a ☐

www.misskoh.com

23.

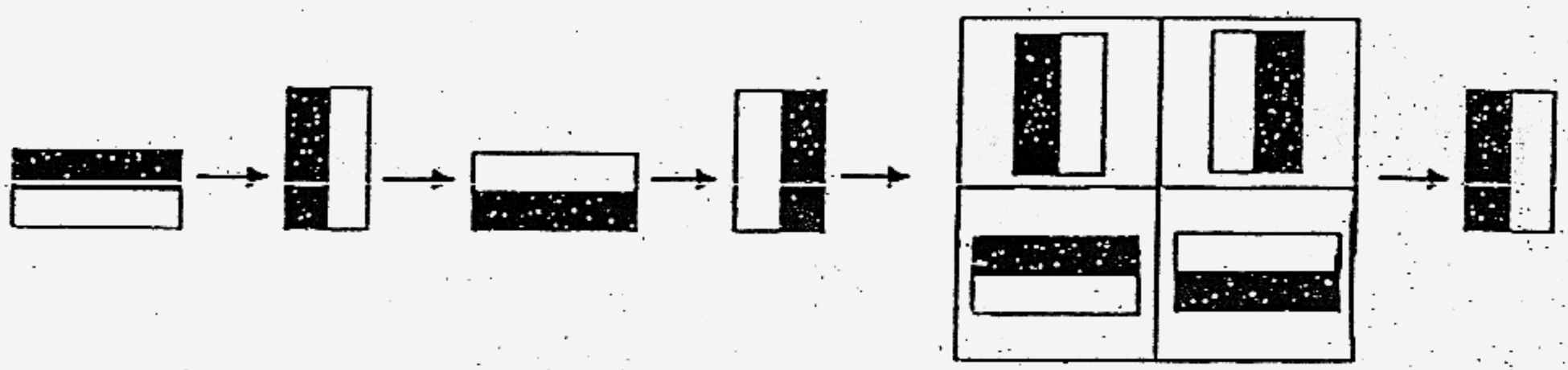

Look at the pattern.
What comes next?
Circle the correct answer in the box.

24. Complete the following with a **multiplication** sentence.

3 + 3 + 3 + 3 + 3 + 3 + 3 + 3 = ☐ ○ ☐ = ☐

25.

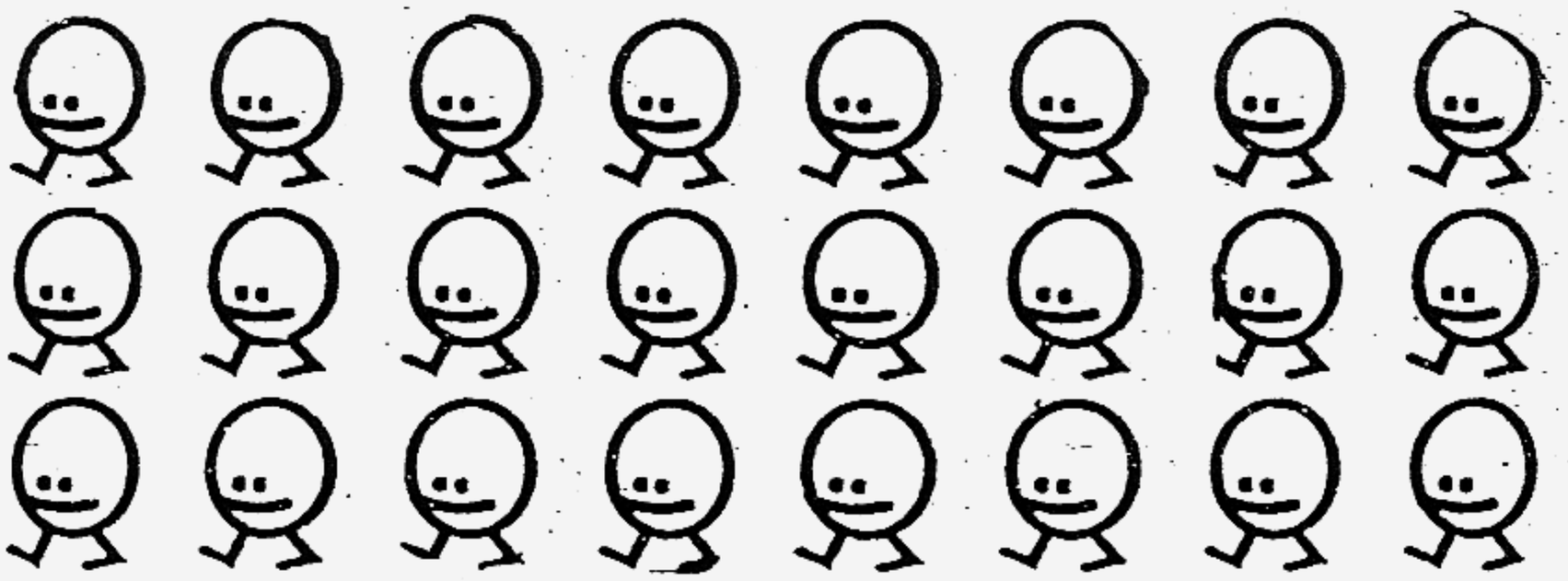

Bala had 24 toy eggs.
He put 4 toy eggs into each box.
How many boxes did he use altogether?

He used ☐ boxes altogether.

www.misskoh.com

26.

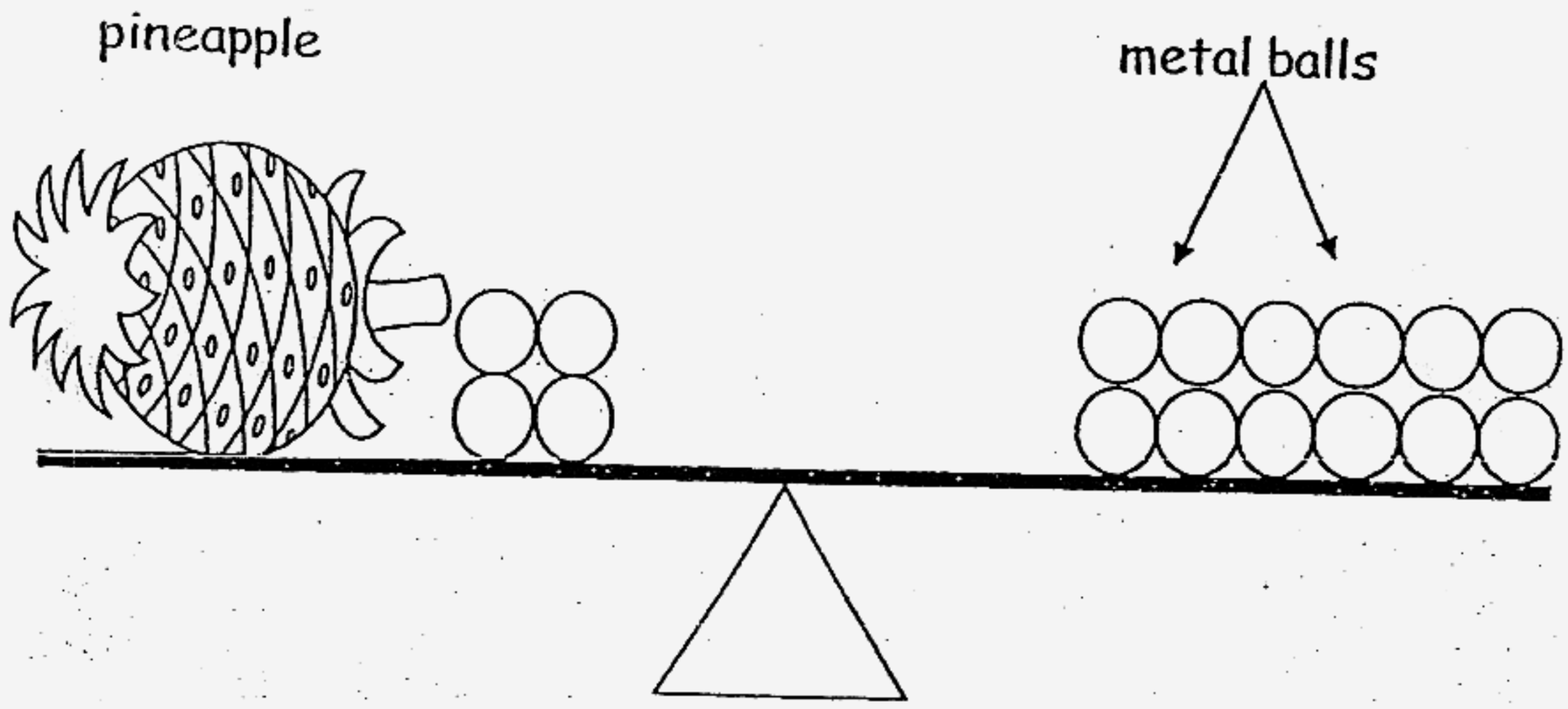

Each ◯ stands for 1 metal ball.

The mass of the pineapple is ☐ metal balls.

27.

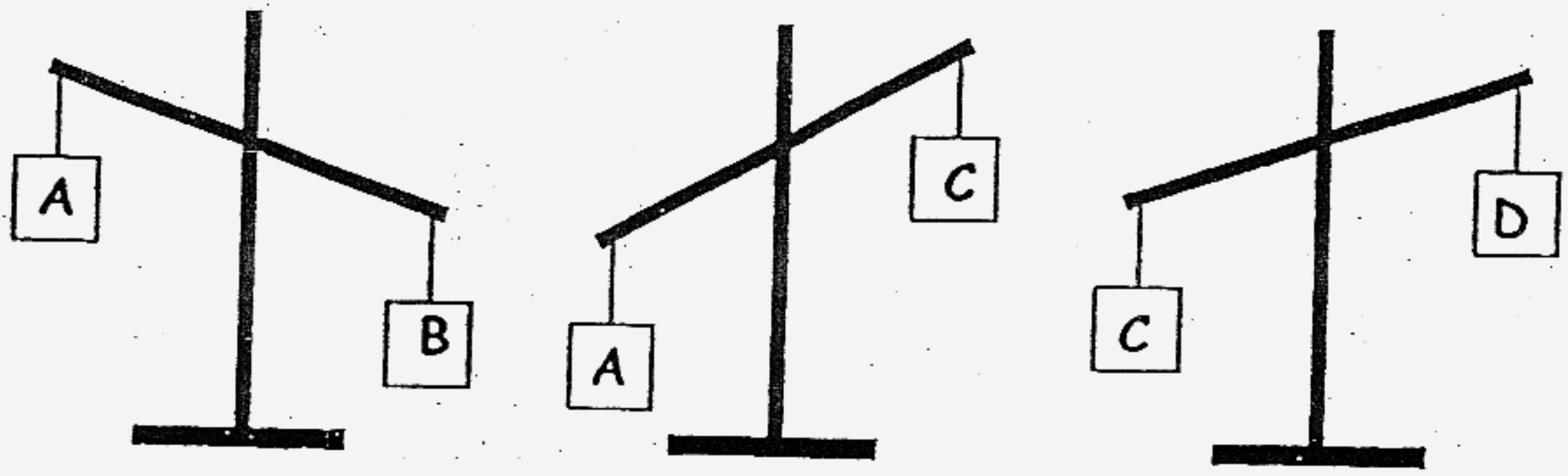

The heaviest object is Box ☐

www.misskoh.com

28.

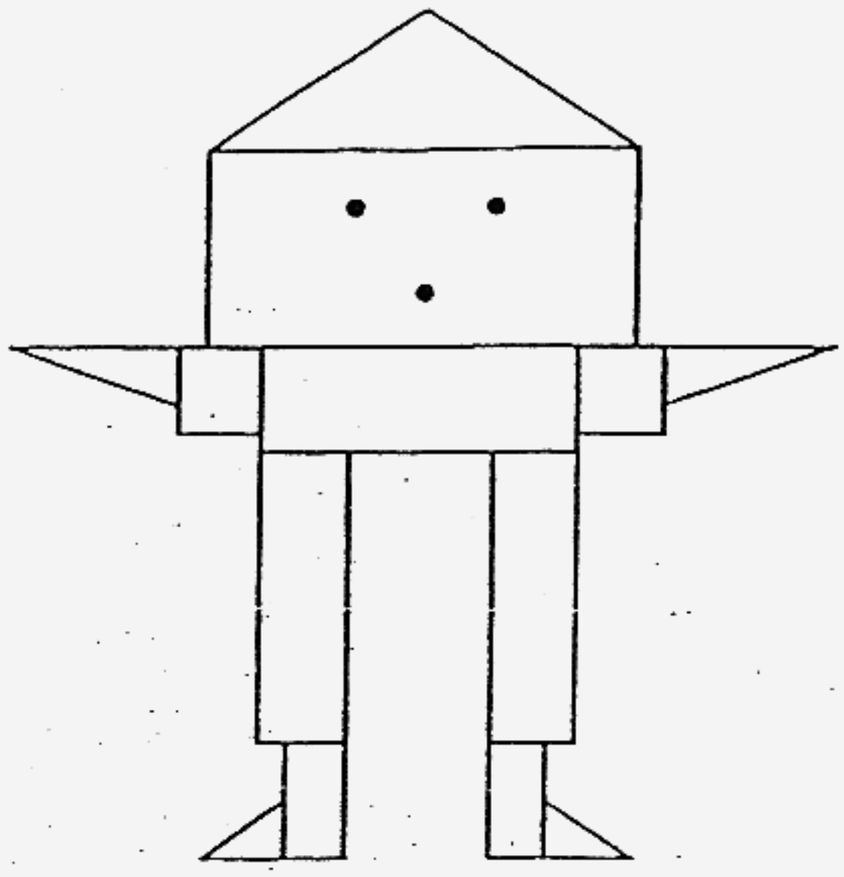

a) The robot is made up of ☐ rectangles.

b) It is also made up of ☐ <u>more</u> triangles than squares.

29.

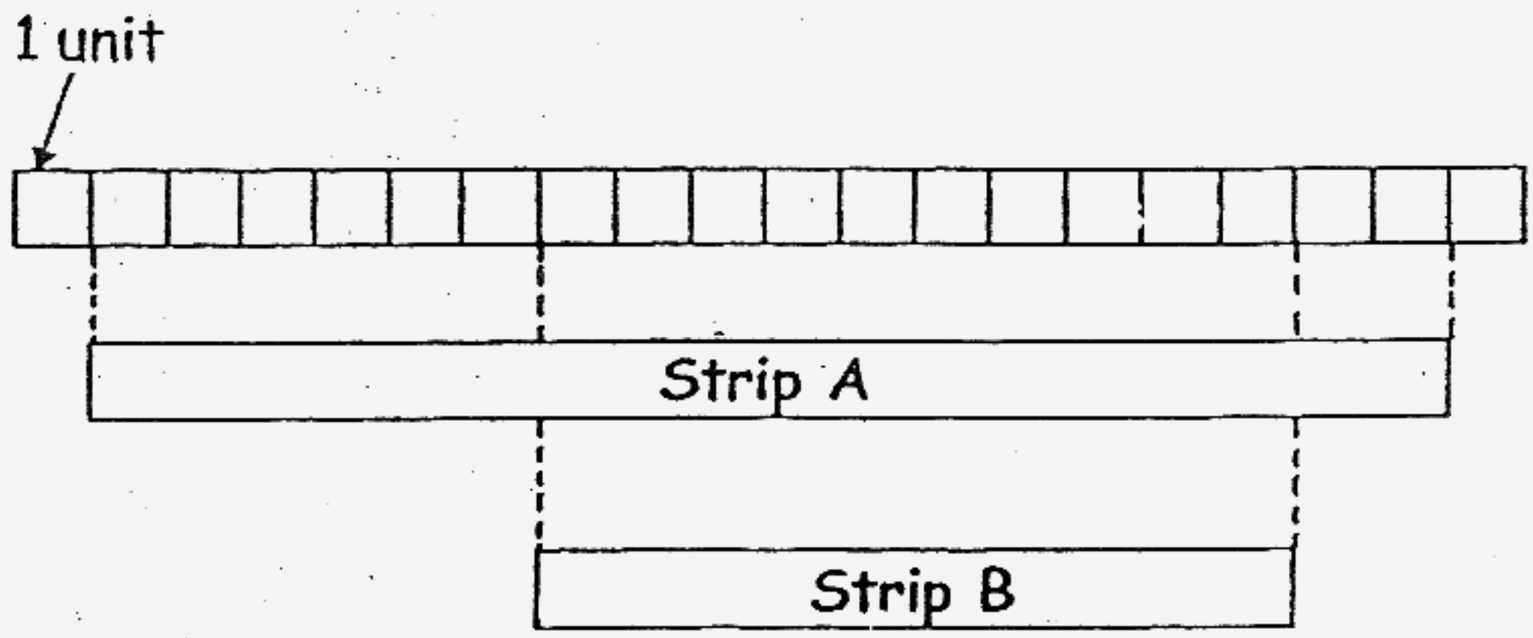

Strip B is ☐ units <u>shorter</u> than Strip A.

www.misskoh.com

30. Use the numbers in the box to form
<u>1 addition</u> and <u>1 subtraction</u> sentences .
Use <u>each</u> number only <u>once</u>.

9	7	4	10	5	17

a) □ ○ □ = □

b) □ ○ □ = □

31.

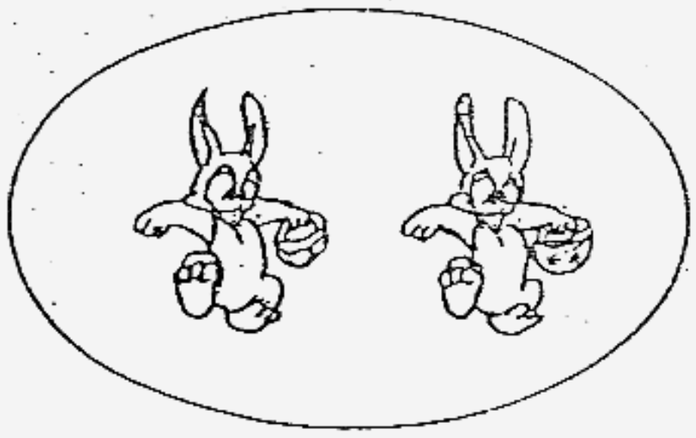

Mrs Tan buys 10 stickers for her daughter.
Each sticker shows 2 rabbits.

How many rabbits are there on the 10 stickers?

There are □ rabbits on the 10 stickers.

www.misskoh.com

32.

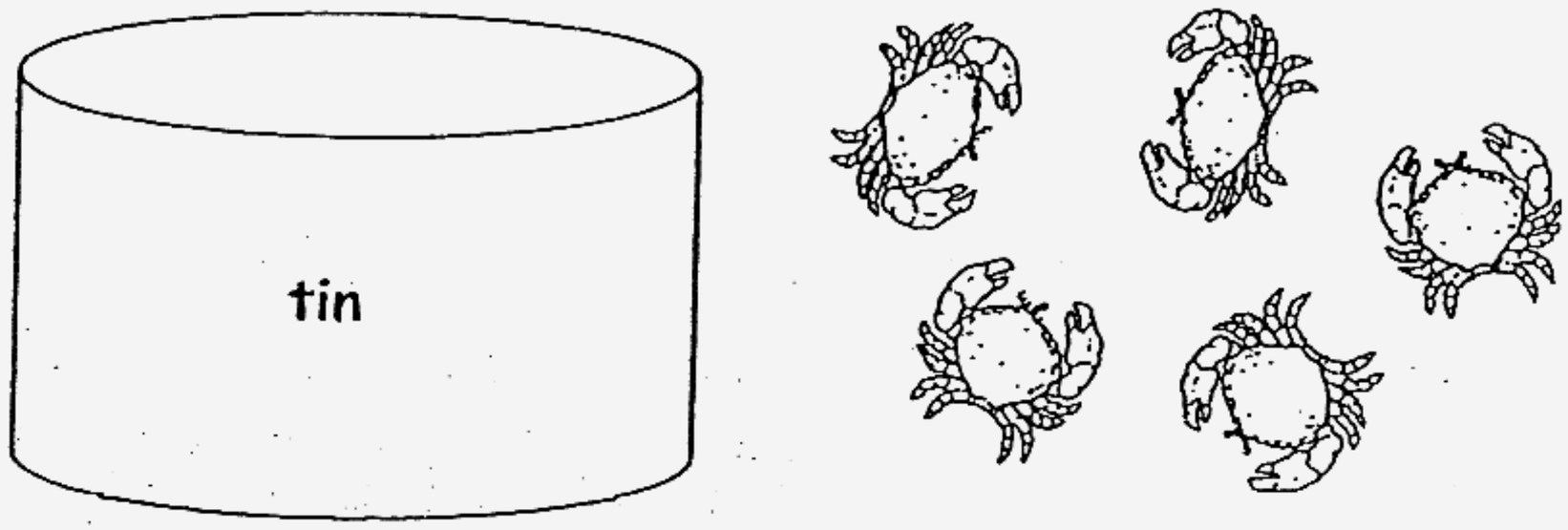

There are 9 crabs in the tin and a few crabs outside.
How many crabs are there altogether?

There are ☐ crabs altogether.

33.

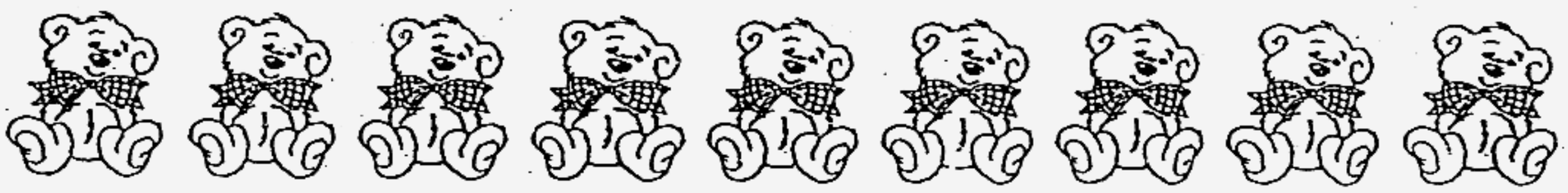

Jane shares 9 care bears with her 2 sisters.

Each child gets ☐ care bears.

34.

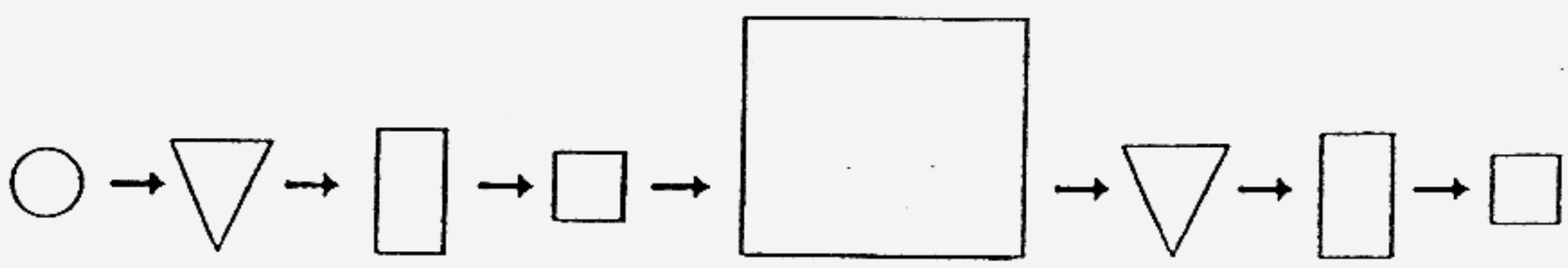

Draw the missing shape in the box to complete the pattern.

www.misskoh.com

35. 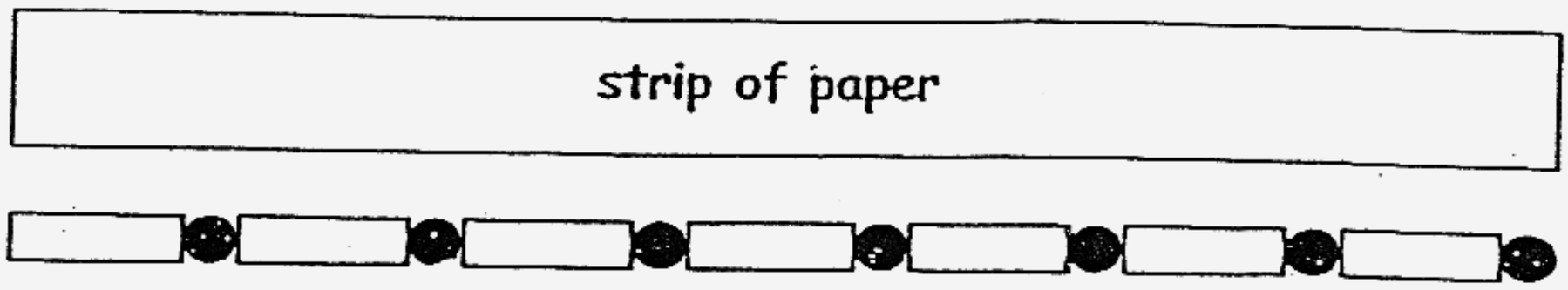

The length of the strip of paper is the <u>same</u> as

the length of 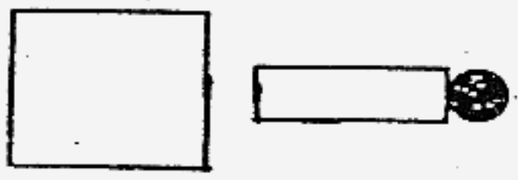

36.

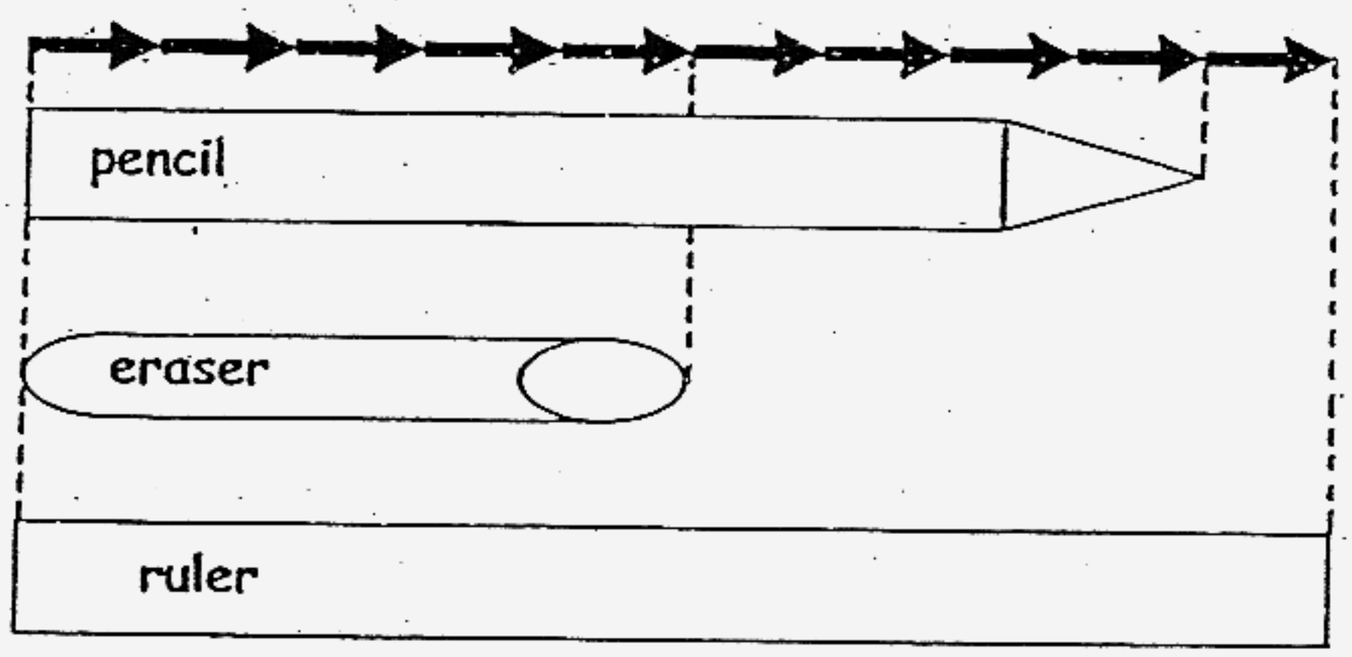

Each → stands for 1 unit.

The total length of the pencil and the eraser is

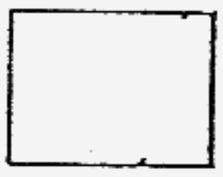 units <u>longer</u> than the ruler.

37. Raju had some story books.
He gave Billy 6 story books.
He had 13 story books left.
How many story books had he <u>at first</u>?

He had 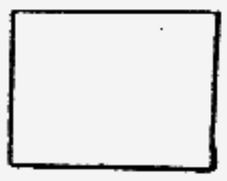 story books at first.

www.misskoh.com

38.

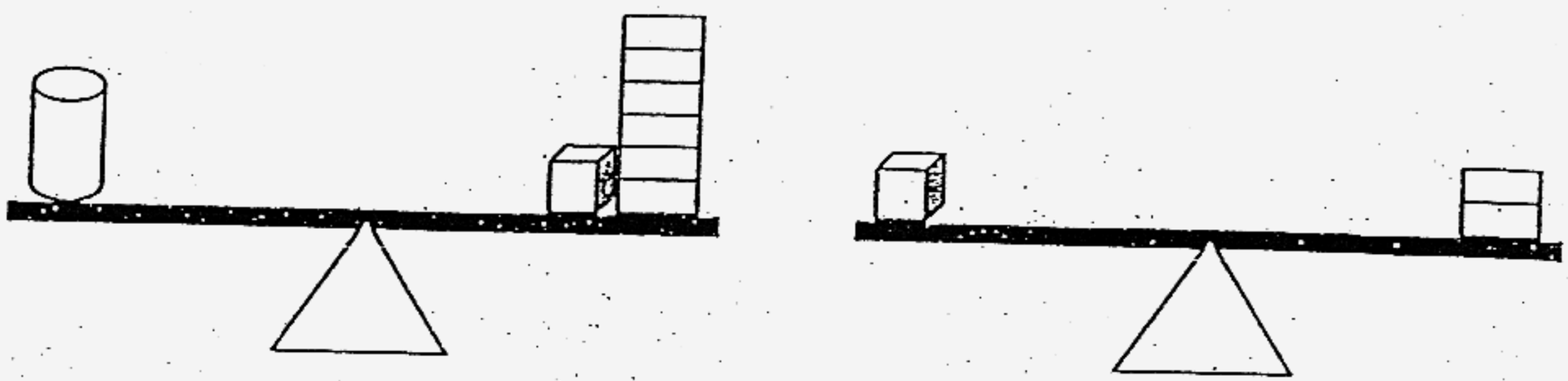

Each ▭ stands for 1 unit.

The mass of ▭ is ☐ units <u>more</u> than the mass of ▭

39.

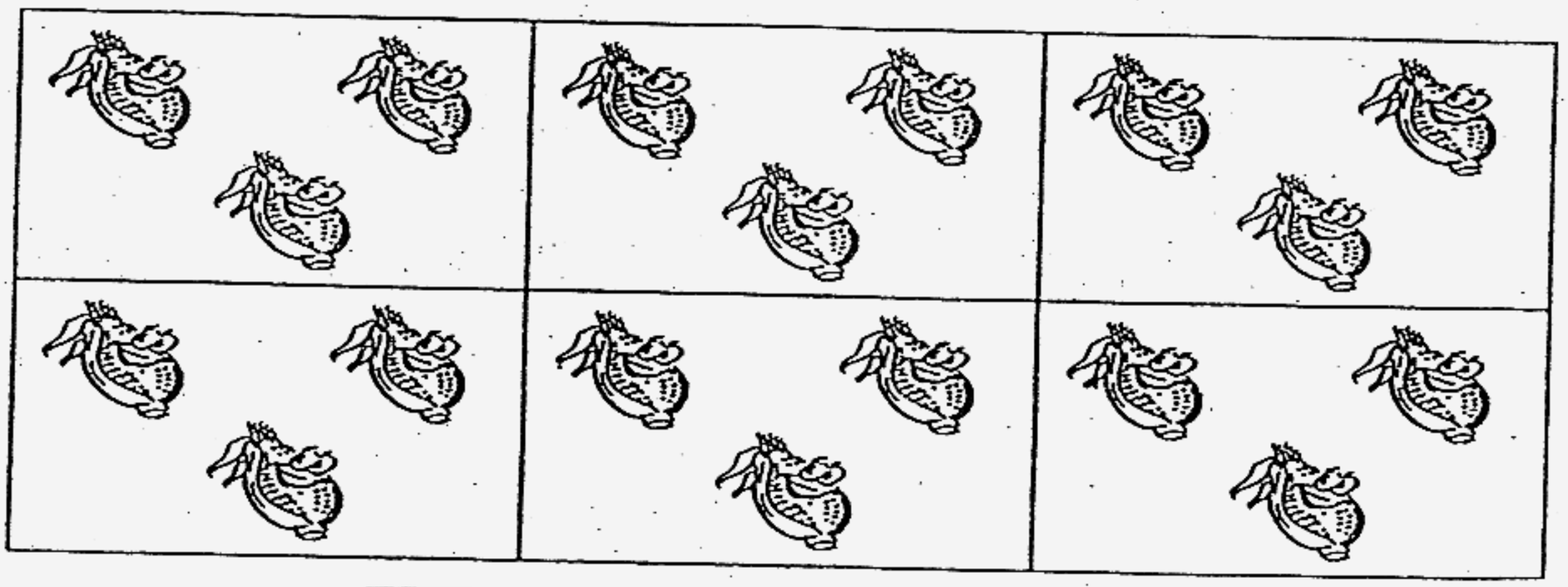

There are 18 corns in 6 groups.
Ali rearranges them.
He puts them into groups of 9.
How many groups of 9 corns are there?

There are ☐ groups of 9 corns.

www.misskoh.com

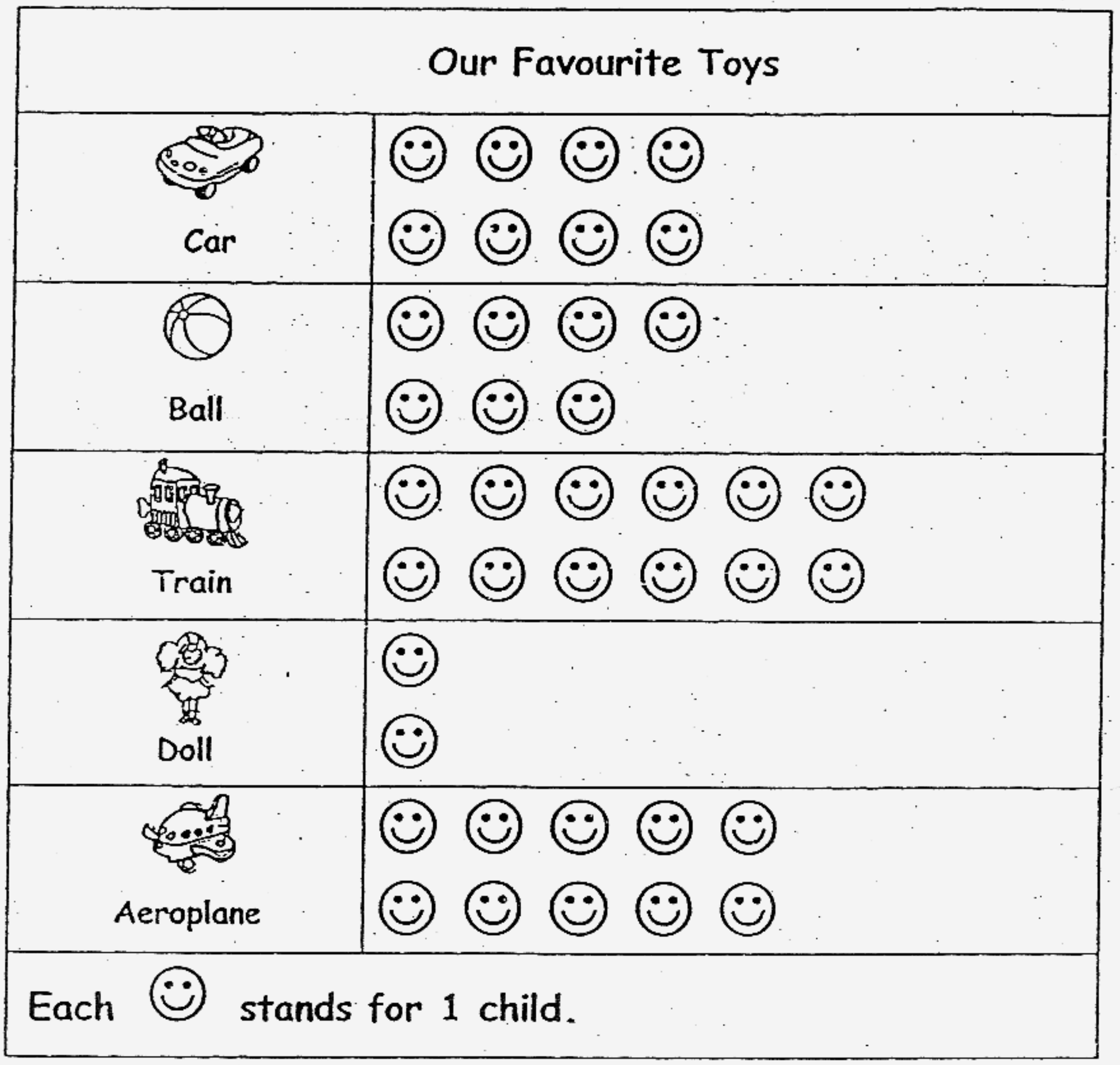

Study the picture graph below and use it to answer Questions 40, 41 and 42.

40. [ ] fewer children like playing with balls than trains.

41. The least popular toy is the [ ]

42. The total number of children who like cars and dolls is the same as the number of children who like playing with [ ]

www.misskoh.com

Section B (4X4=16 marks)

Questions 43 to 46 carry 4 marks each. For each question, show your number sentence clearly in the space provided and write your answer in the given box.

43. Peter collected 90 stamps.
Tim collected 5 stamps less than Peter.
How many stamps did Tim collect?

Tim collected ☐ stamps.

44. Mary sold 8 cookies.
Susan sold 7 more cookies than Mary.

a) How many cookies did Susan sell?

She sold ☐ cookies.

b) How many cookies did the two girls sell in all?

They sold ☐ cookies.

www.misskoh.com

45. There are 2 curry puffs on a plate.
How many curry puffs are there on 8 plates?

There are ☐ curry puffs on 8 plates.

46.

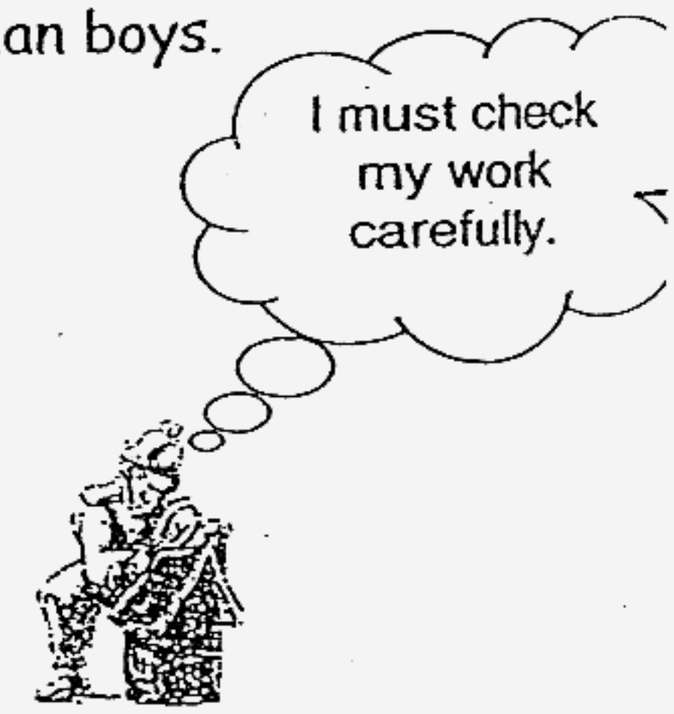

There were 30 pupils in the class. 18 of them were boys.
a) How many girls were there?

There were ☐ girls.

b) How many <u>fewer</u> girls than boys were there?

There were ☐ fewer girls, than boys.

*** End of Paper ***

www.misskoh.com

Answer Sheets

1)33 2)85,63,37,13 3)8 4)69,71,73,75,77,79

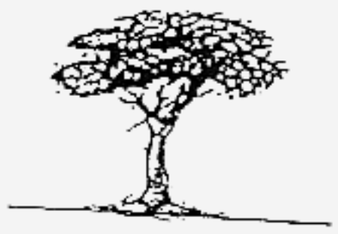

5) 6)48 7)81 8)41→31→29

9)1 & 39, 30 & 10 10)9+12=21 11)16 12)39

13)79 14)22

15. Draw an apple in the 4th box.

15)

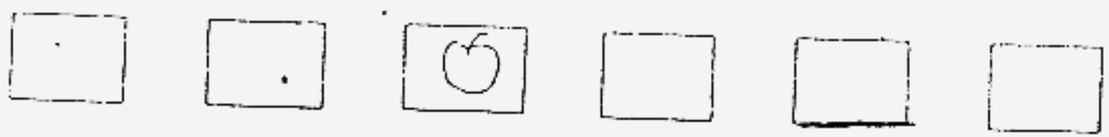

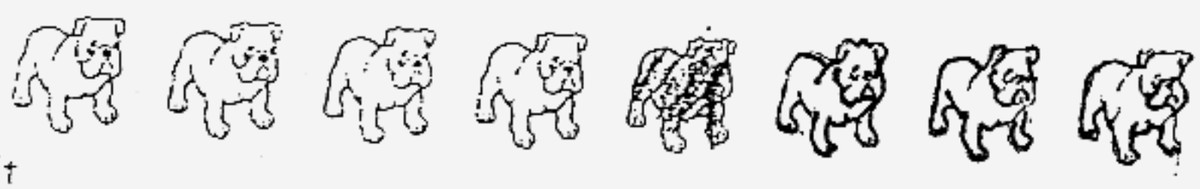

16) Left

17)17 18)9 19)17 20)Ravi 21)3 22)circle

23)

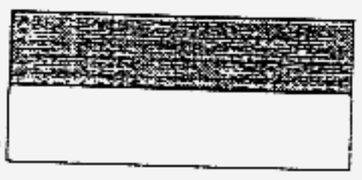

24)8 x 3=24 25)6 26)8 27)B

28)a.6 b.3 29)8

30)a.10+7=17 b.9-4=5 31)20 32)14 33)3

34)

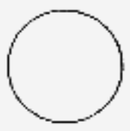

35)7 36)4 37)19 38)6

39)2 40)5 41)Doll 42)Aero plane

43)90-5=85 44)a.8+7=15 b.8+15=23

45)8x2=16 46)a.30-18=12 b.18-12=6

www.misskoh.com